LA MISURA DEL TEMPO
L'OROLOGIO

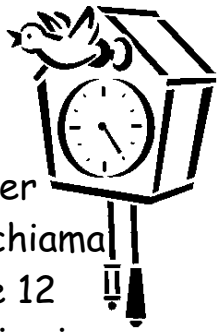

L'orologio è uno strumento che **misura il tempo**. Lo usiamo per sapere l'orario. La parte anteriore (davanti) dell'orologio si chiama quadrante. Sul quadrante ci sono due lancette che ruotano e 12 numeri. La lancetta corta segna le **ore**. La lancetta lunga indica i **minuti**.
Mentre la lancetta corta si sposta di un'ora, quella lunga compie un giro completo.

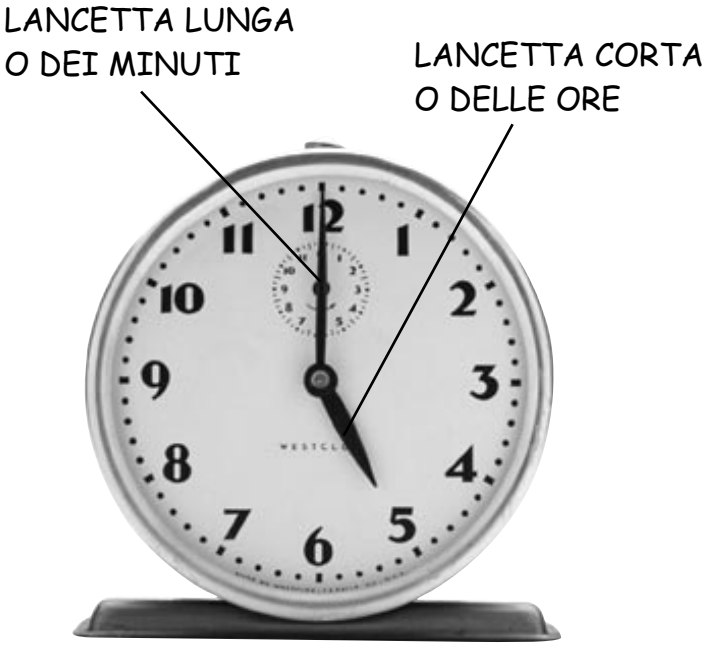

La lancetta dei minuti è sul 12 e quella delle ore è sul 5.
Questo orologio segna le cinque.

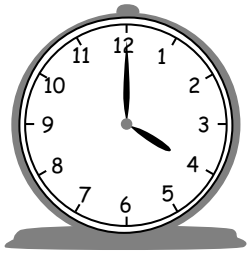

La lancetta dei minuti è sul 12 e quella delle ore è sul 4. Che ora è?

_____

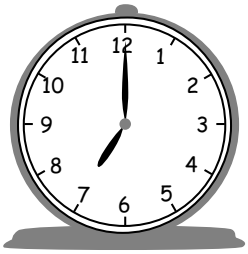

La lancetta dei minuti è sul 12 e quella delle ore è sul 7. Che ora è?

_____

LA MISURA DEL TEMPO
L'OROLOGIO

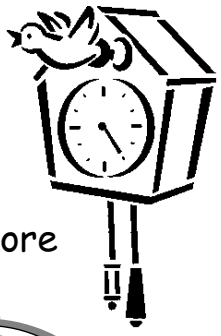

Osserva bene questi orologi, dove si trova la lancetta dei minuti? E quella delle ore? Scrivi sotto ad ogni orologio che ore sono.

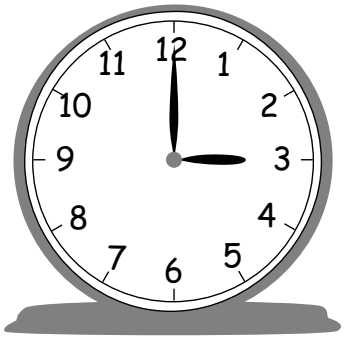

_____

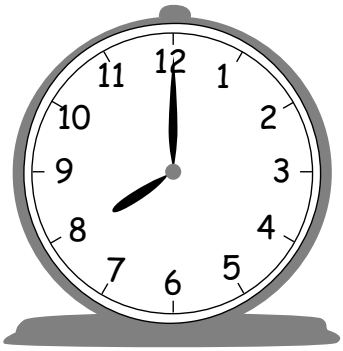

_____

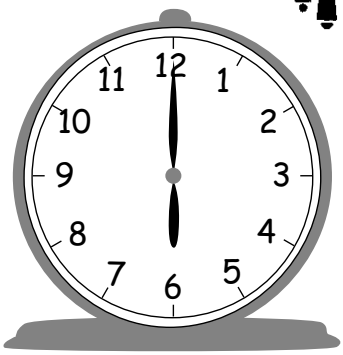

_____

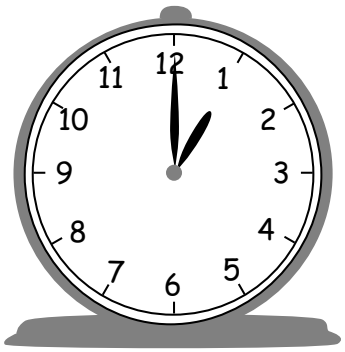

_____

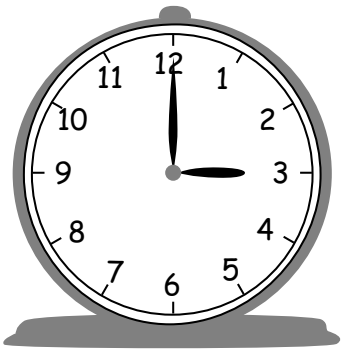

_____

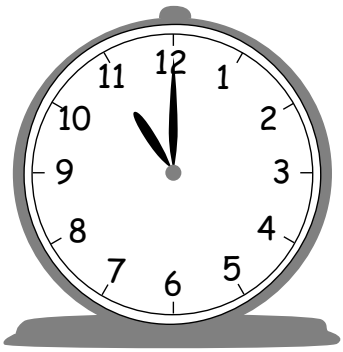

_____

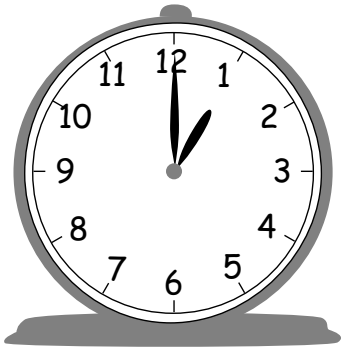

_____

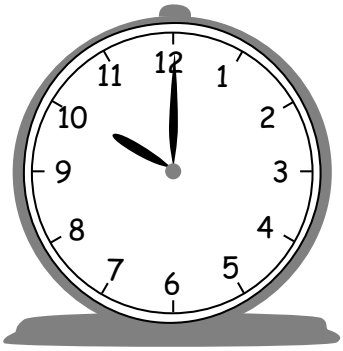

_____

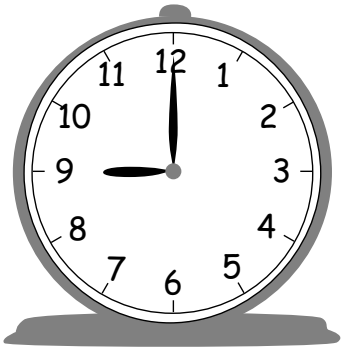

_____

LA MISURA DEL TEMPO
L'OROLOGIO

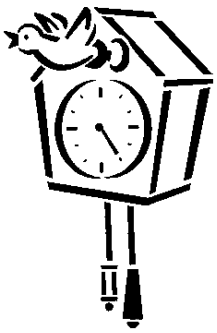

Disegna sugli orologi:

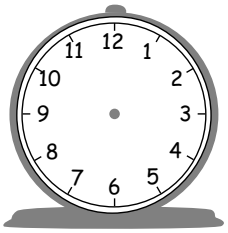

le quattro

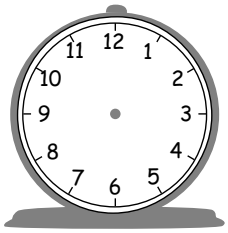

le undici

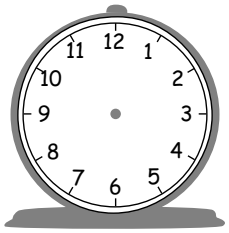

le due

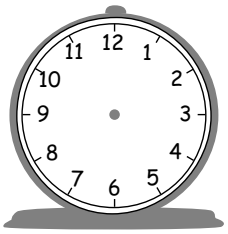

le nove

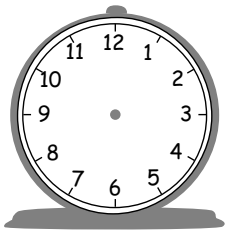

le sei

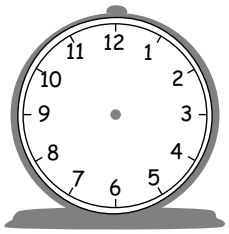

le dodici

L'orologio numerico o digitale, cioè quello senza le lancette, scrive le ore intere ad esempio così: sono le dieci - 10:00
Disegna le lancette in modo che ciascun orologio indichi la stessa ora dell'orologio digitale.

1:00

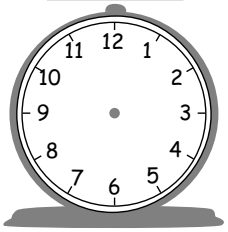

10:00

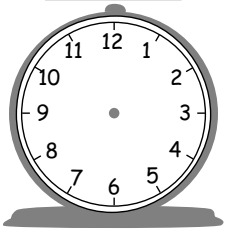

2:00

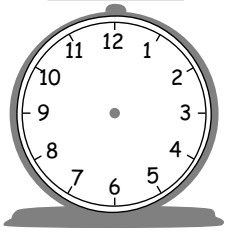

8:00

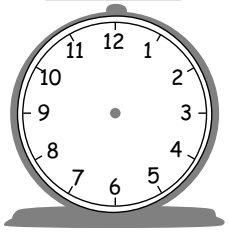

3:00

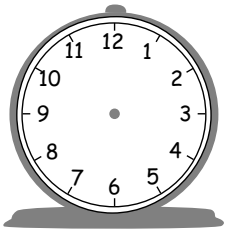

5:00

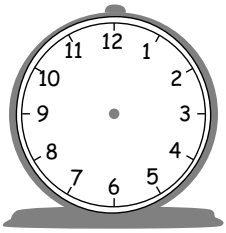

12:00

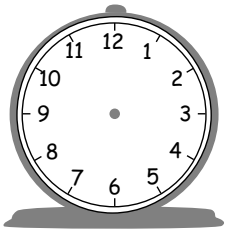

7:00

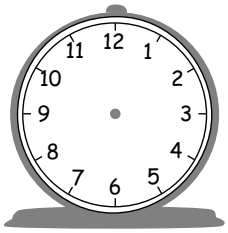

LA MISURA DEL TEMPO
L'OROLOGIO

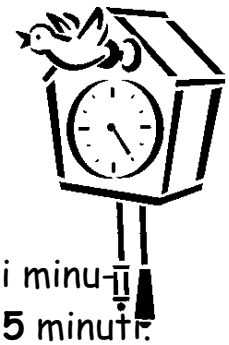

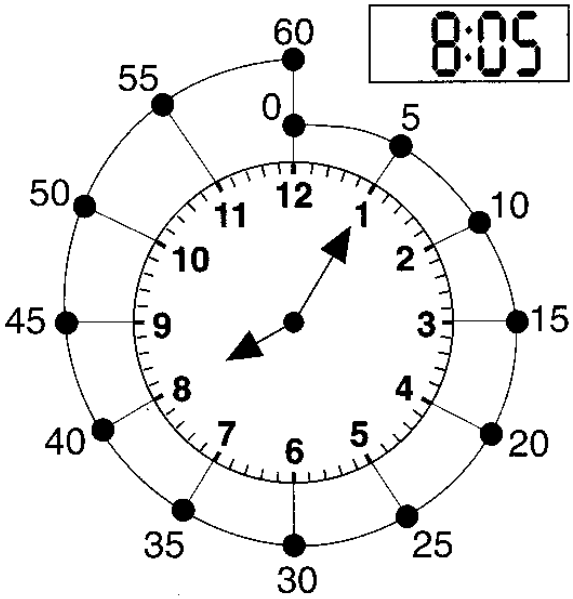

Osserva:

La lancetta grande segna i minuti. Quando è sull'**1**, indica **5** minuti. Quando è sul **2**, indica **10** minuti (5x2=10), quando è sul **3** ..... L'orologio qui a fianco segna 5 minuti dopo le 8, noi diciamo: Sono le 8 e 5.
In un'<u>ora</u> ci sono **60 minuti**.
In <u>mezz'ora</u> ci sono **30 minuti**, infatti, la metà di 60 è 30.
In un <u>quarto d'ora</u> ci sono **15 minuti**. Infatti un quarto di 60 è 15 (60:4=15) e 15x4=60

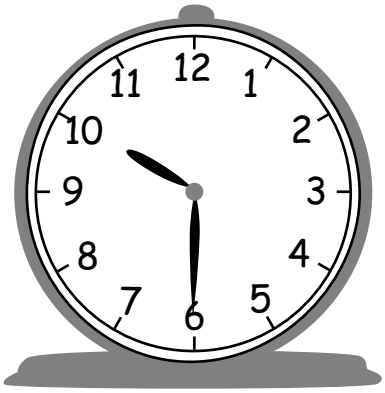

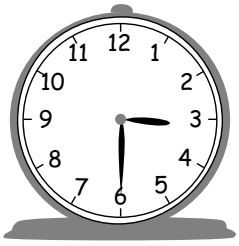

La lancetta dei minuti è sul 6, cioè sulla mezz'ora, cioè 30 minuti (5x6=30), l'orologio segna le 10 e 30, oppure le dieci e mezza, l'orologio digitale scrive così 10:30-

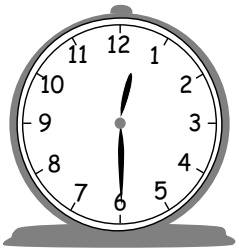

La lancetta dei minuti è sul 6 e quella delle ore è un po' dopo le 3.
Che ora è?

_____

La lancetta dei minuti è sul 6 e quella delle ore è un po' dopo le 12..
Che ora è?

_____

LA MISURA DEL TEMPO
L'OROLOGIO

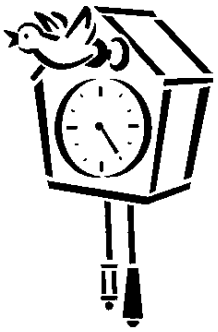

Che ore sono? Cerchia l'orario giusto.

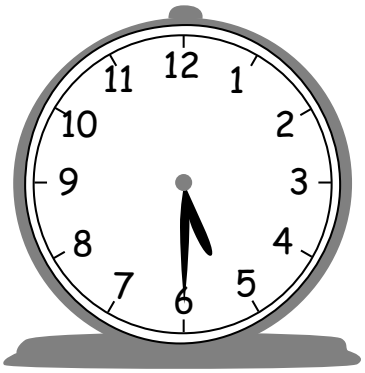

3:30 5:30

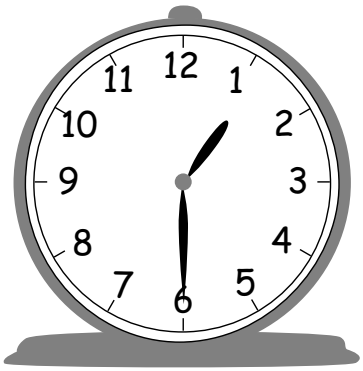

6:30 1:30

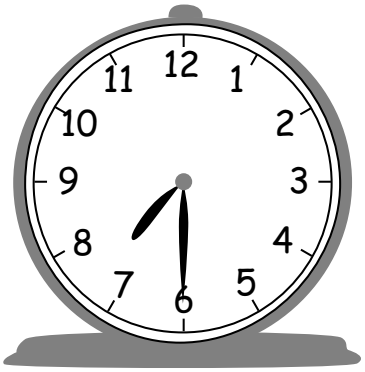

7:30 9:30

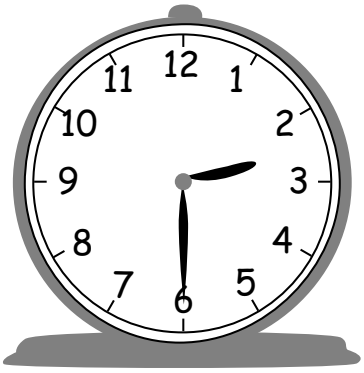

10:30 2:30

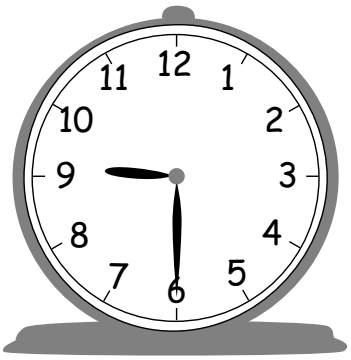

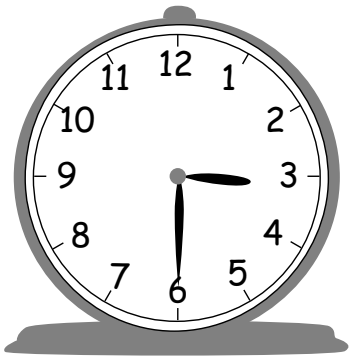

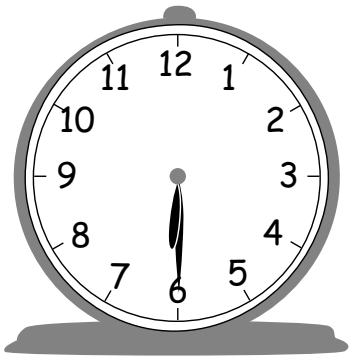

Che ore sono? Scrivilo sotto agli orologi.

_____ _____ _____

LA MISURA DEL TEMPO
L'OROLOGIO

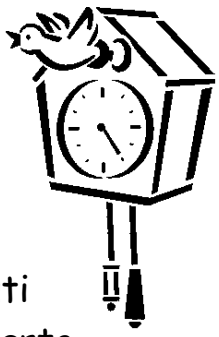

IL QUARTO D'ORA

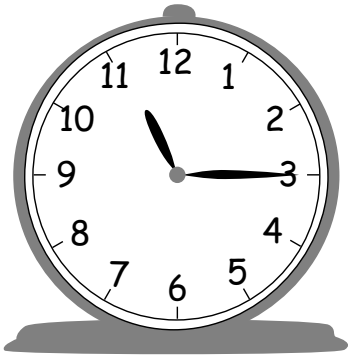

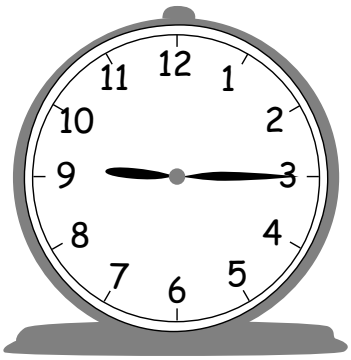

La lancetta dei minuti è sul 3, cioè sul quarto d'ora, 15 minuti (5x3=15), l'orologio segna le 11 e 15, oppure le undici e un quarto, l'orologio digitale scrive così 11:15

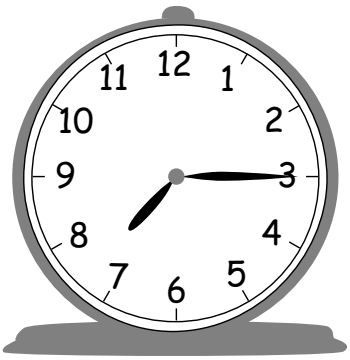

La lancetta dei minuti è sul 3 e quella delle ore è un po' dopo le 9. Che ora è?

_____

La lancetta dei minuti è sul 3 e quella delle ore è un po' dopo le 7. Che ora è?

_____

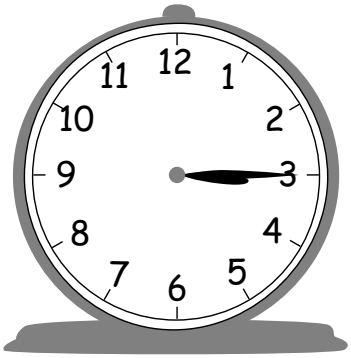

Sono le _____

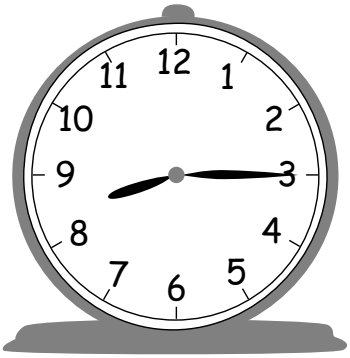

Sono le _____

LA MISURA DEL TEMPO
L'OROLOGIO

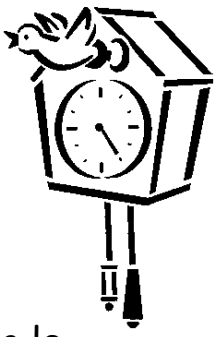

DI 5 MINUTI IN 5 MINUTI .....

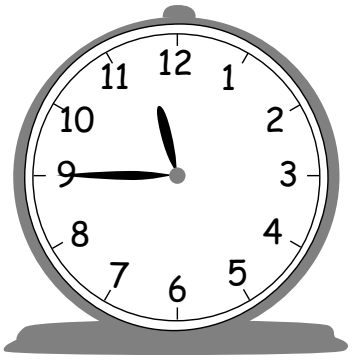

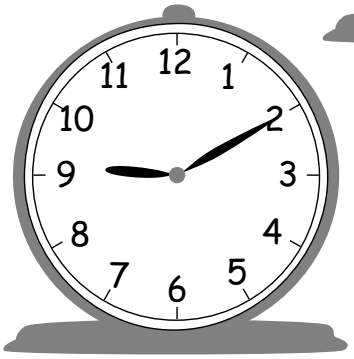

La lancetta dei minuti è sul 9, 9 X 5 = 45 Che ore sono?
Sono le 11 e 45 (11:45). In questo caso si può anche dire sono le undici e tre quarti.

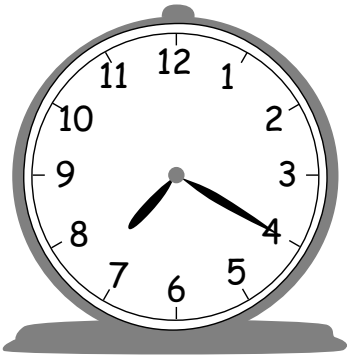

La lancetta dei minuti è sul 2 e quella delle ore è un po' dopo le 9.
5 x 2 = 10 - Sono le 9 e 10

La lancetta dei minuti è sul 4 e quella delle ore è un po' dopo le 7.
5 x 4 = 20 - Sono le 7 e 20

CHE ORE SONO?

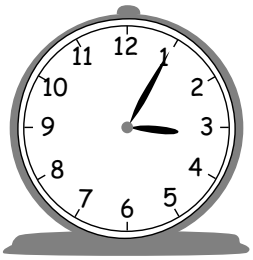

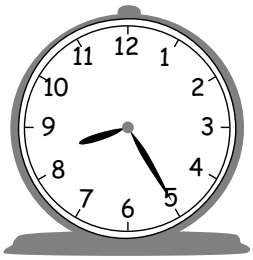

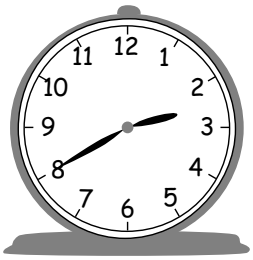

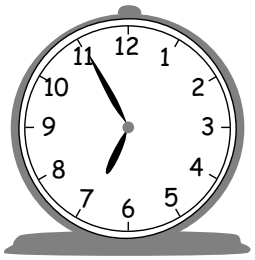

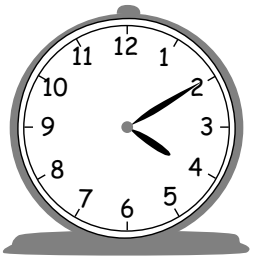

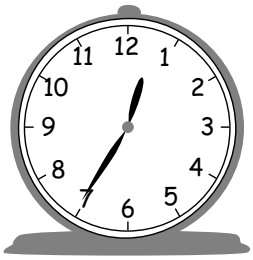

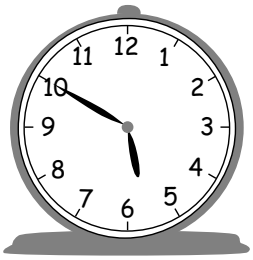

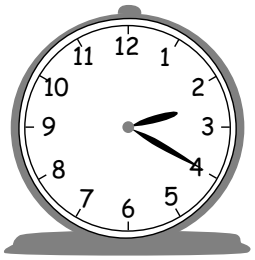

LA MISURA DEL TEMPO
L'OROLOGIO

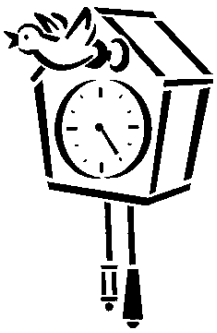

Disegna sugli orologi:

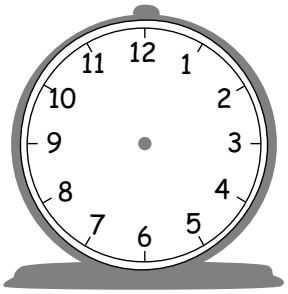

le 3 e 15
si dice anche
_____

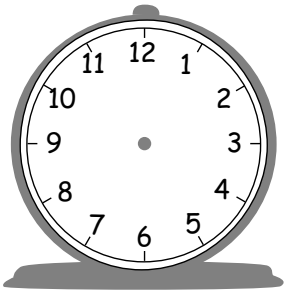

le 12 e 40

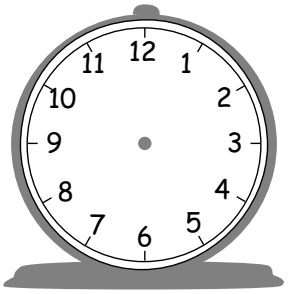

le 9 e 20

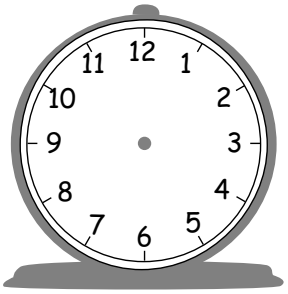

le 7 e 45
si dice anche
_____

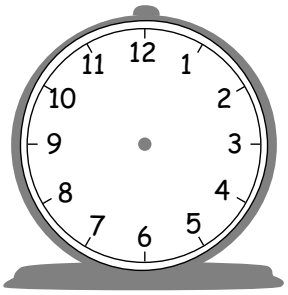

le 5 e 55

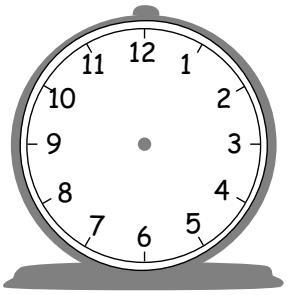

le 11 e 5

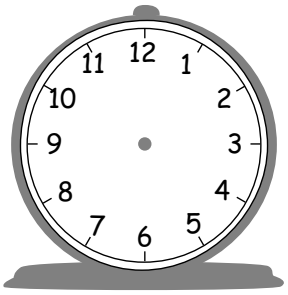

le 9 e 30
si dice anche
_____

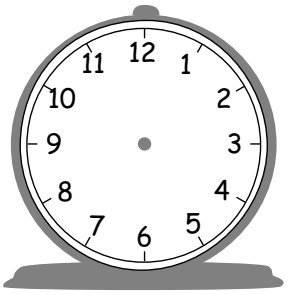

le 10 e 10

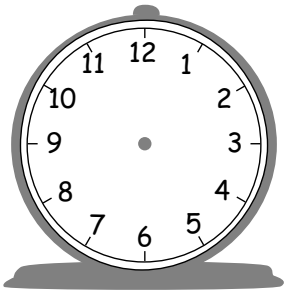

le nove

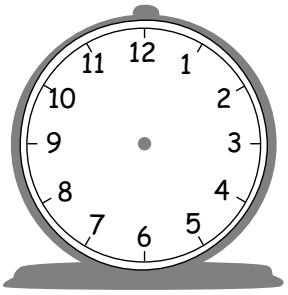

le sei

LA MISURA DEL TEMPO
L'OROLOGIO

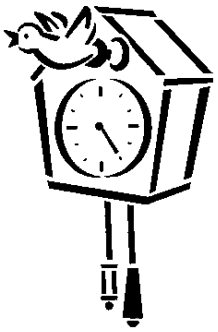

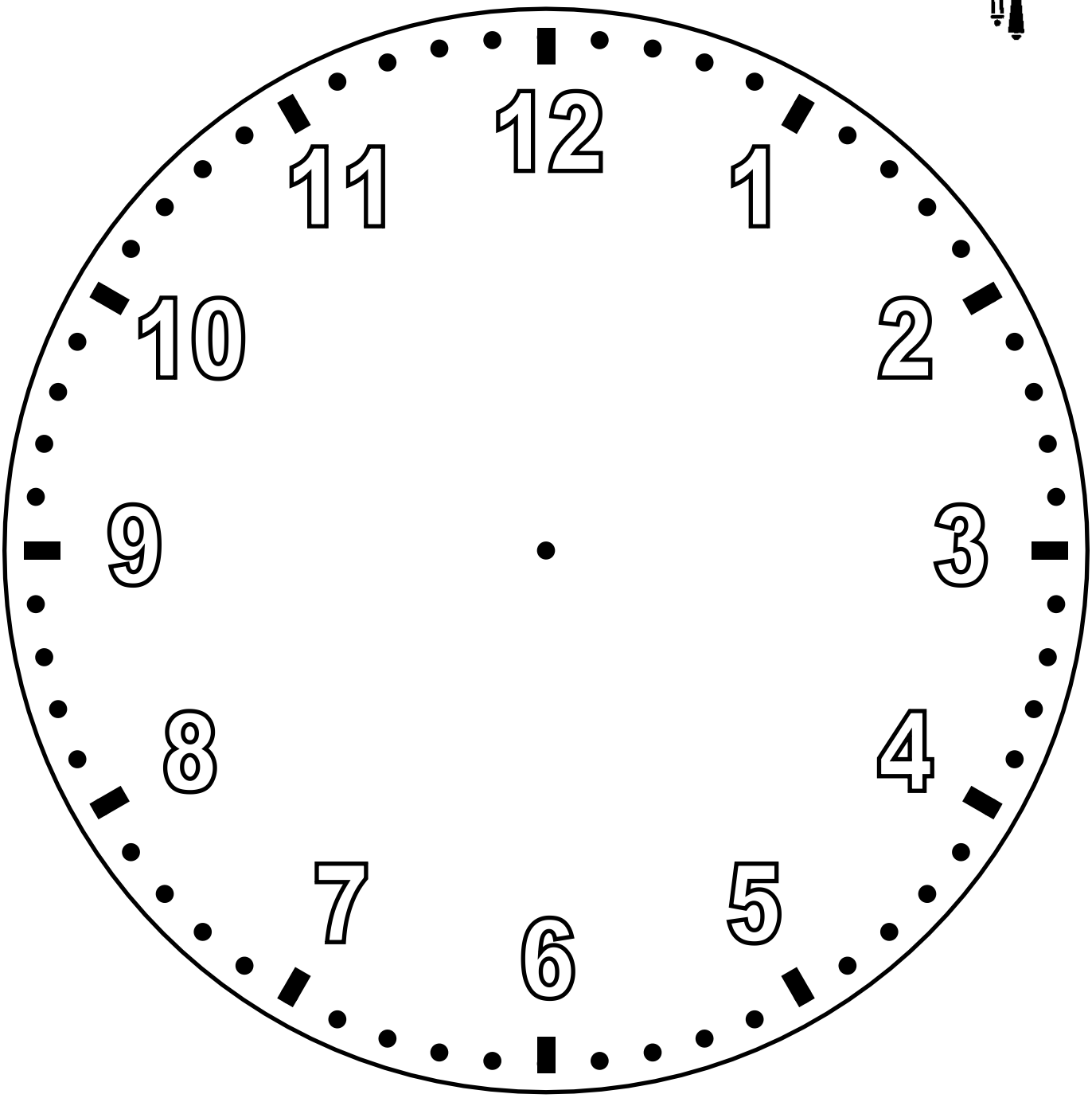

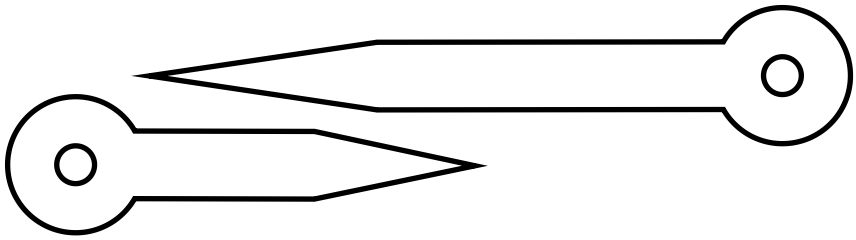

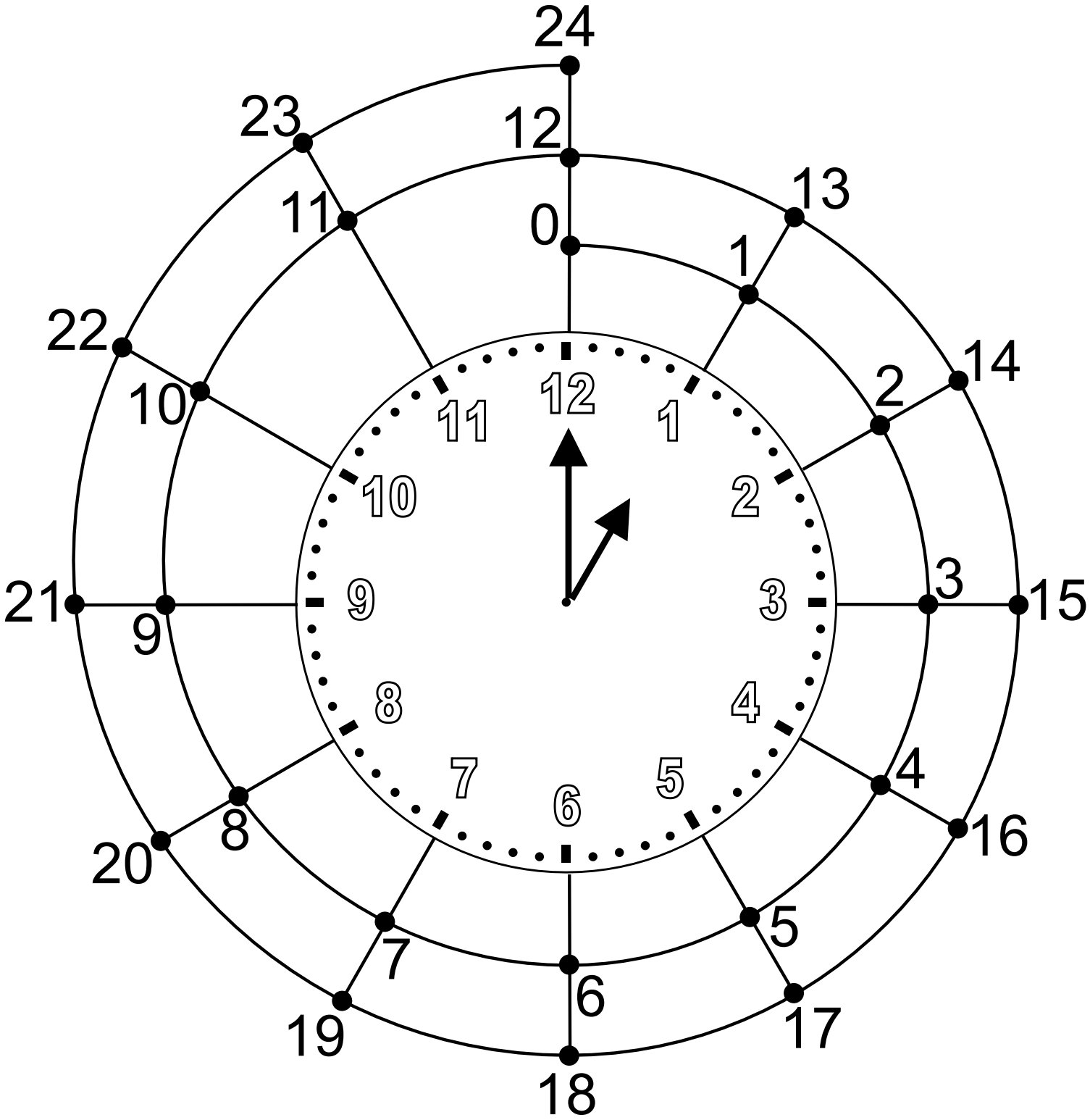

Costruisci il tuo orologio:

24
23
12
13
11
0
1
22
14
10
2
12
11
1
10
2
21
9
3
15
9
3
8
4
7
5
4
8
6
16
20
5
7
6
19
17
18

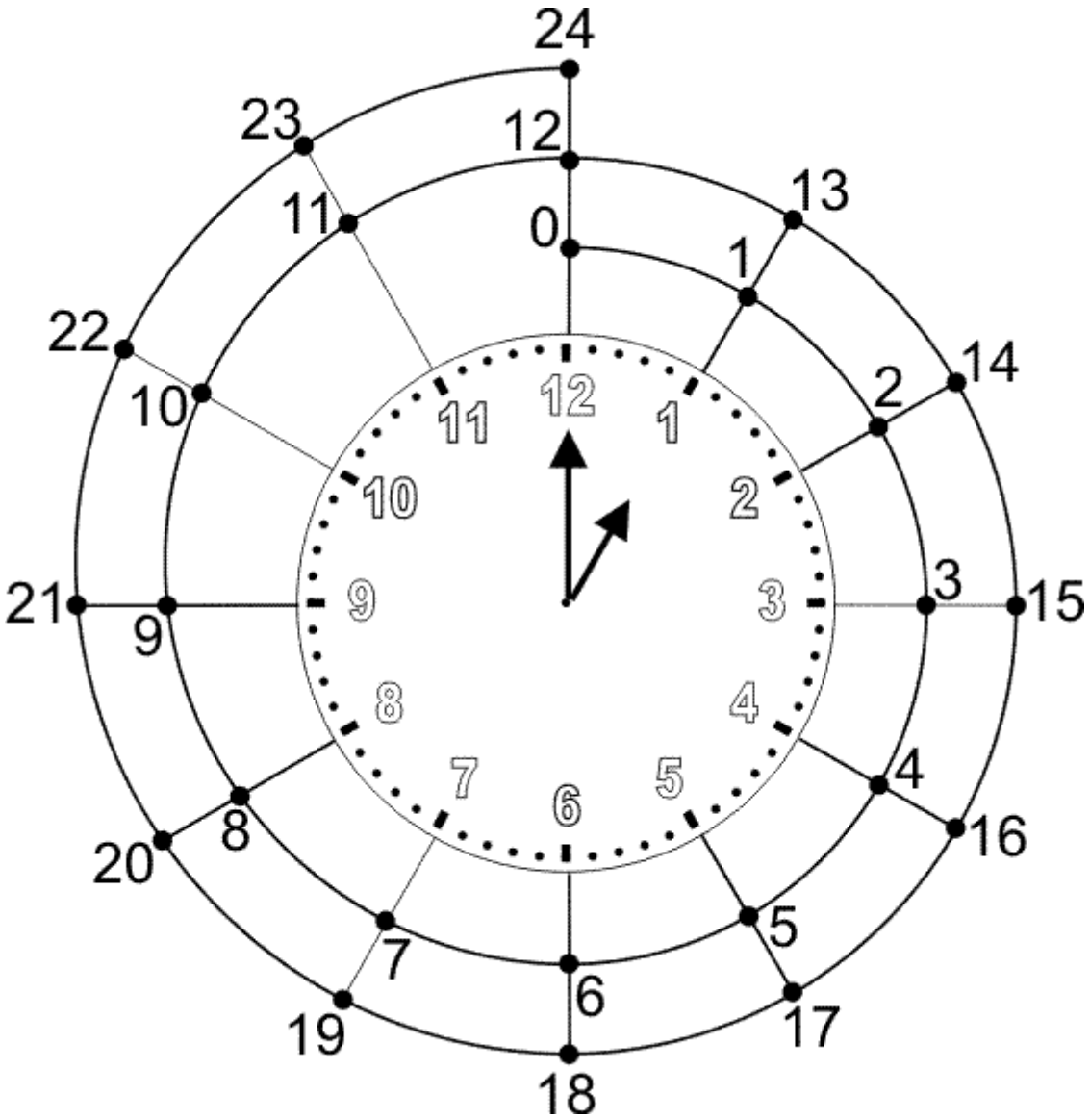
24
23
12
13
11
0
1
22
14
10
2
12
11
1
10
2
21
9
3
15
9
3
8
4
7
5
4
6
8
16
20
5
7
6
19
17
18

LA MISURA DEL TEMPO
L'OROLOGIO

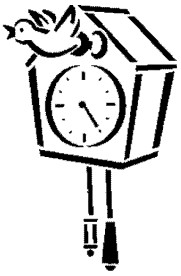

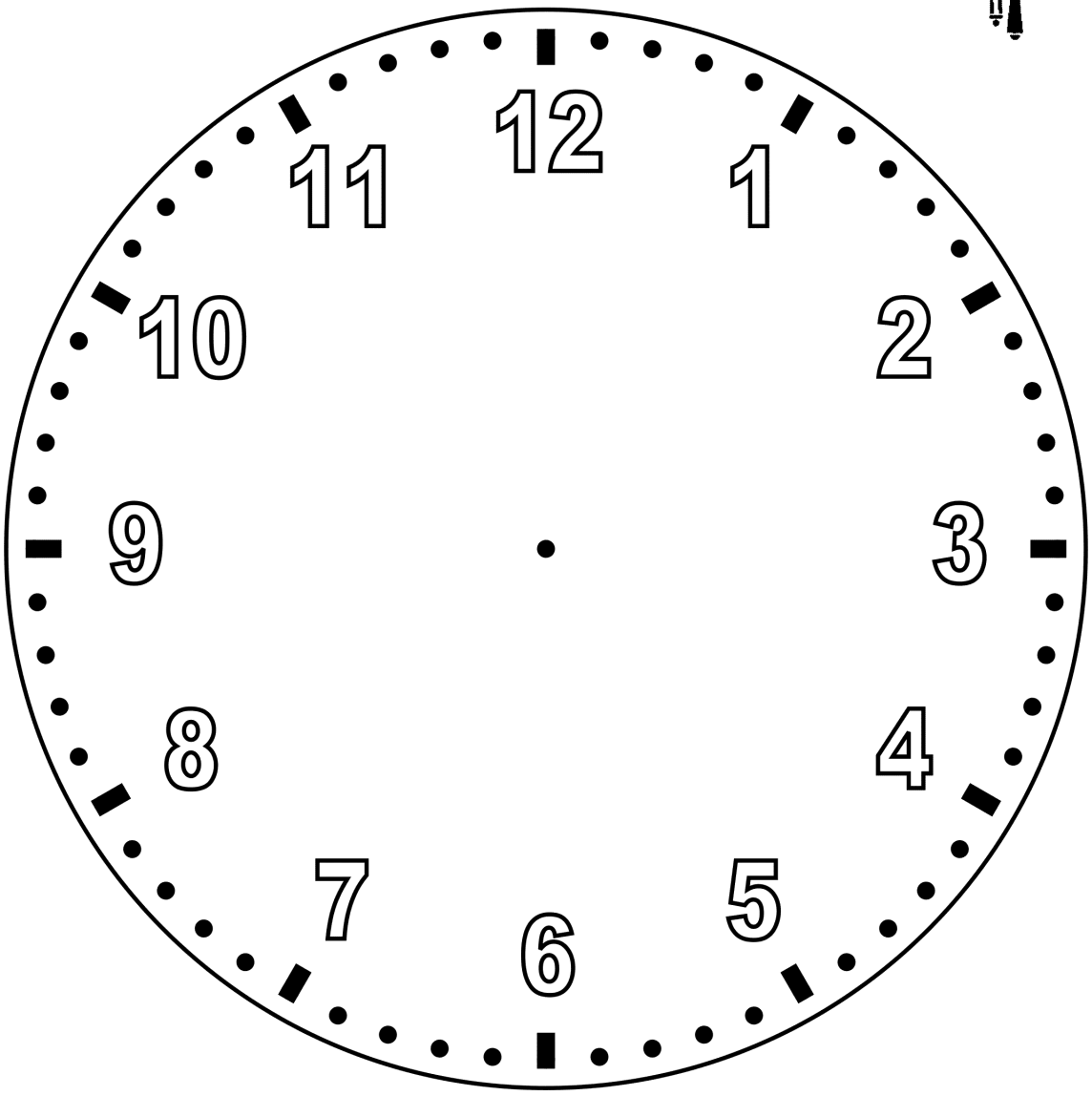

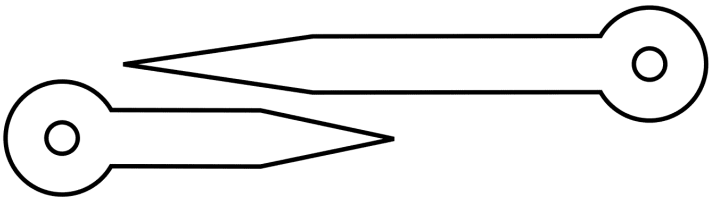

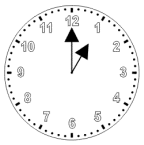

Costruisci il tuo orologio:

1:00

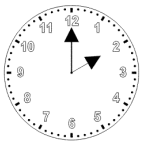
2:00

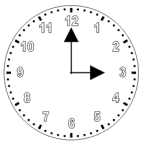
3:00

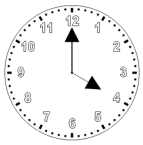
4:00

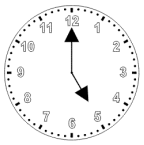
5:00

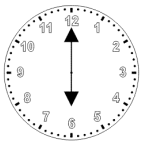
6:00

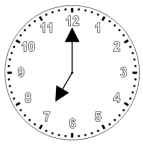
7:00

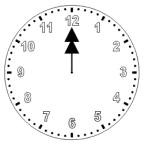
0:00

LA MISURA DEL TEMPO

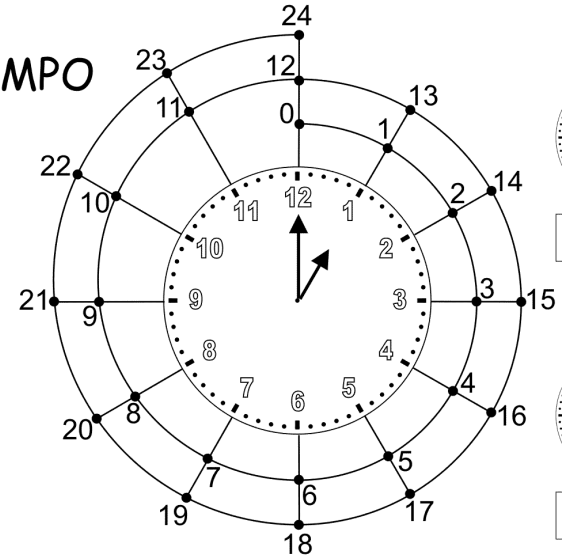

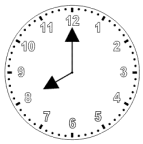

In un giorno ci sono **24** ore. Quando l'orologio segna la ventiquattresima ora diciamo che è **mezzanotte.**

8:00

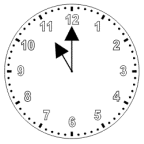
23:00

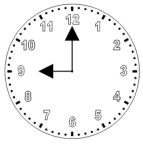
9:00

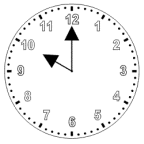
22:00

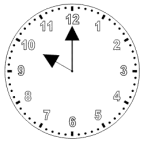

In mezzo giorno ci sono **12** ore. Quando l'orologio segna la dodicesima ora diciamo che è **mezzogiorno.**

10:00

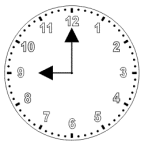

Sul **quadrante** dell'orologio con le lancette, ci sono solo **dodici numeri**.

21:00

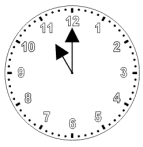

Quando sono le **13**, la lancetta corta (delle ore) è sull'**1**, perché indica un'ora dopo le 12.
Infatti 12 + 1 = 13

11:00

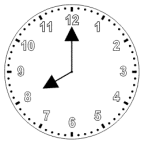
20:00

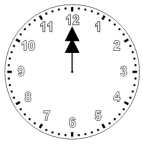

Quando l'orologio **numerico o digitale** indica le **17**, l'orologio con le lancette segna le **5** (5 ore dopo mezzogiorno 12 + 5 = 17).

12:00

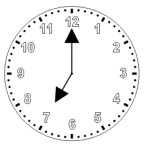
19:00

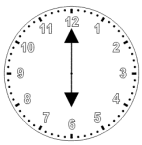
18:00

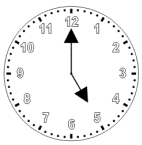
17:00

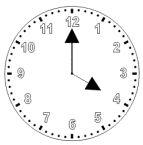
16:00

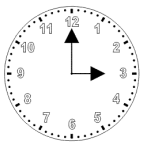
15:00

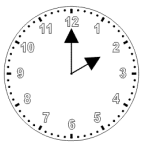
14:00

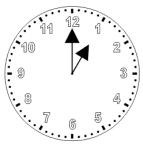
13:00

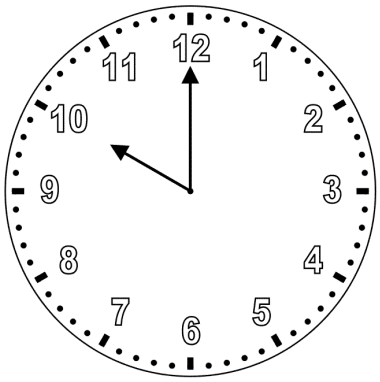

10:00

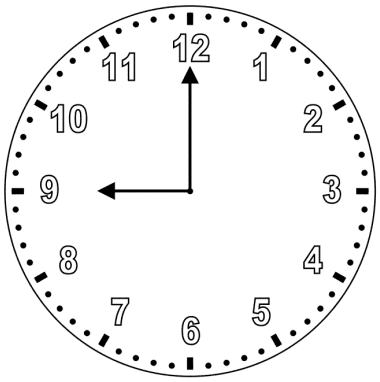

9:00

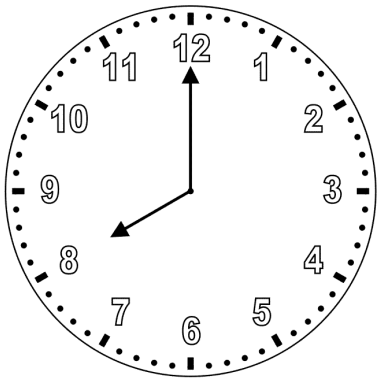

8:00

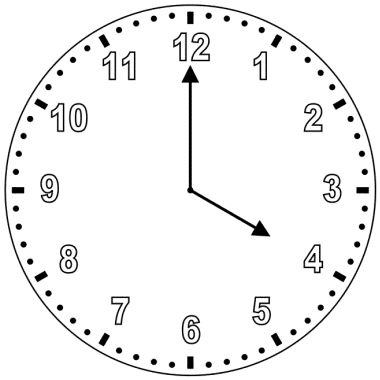

4:00

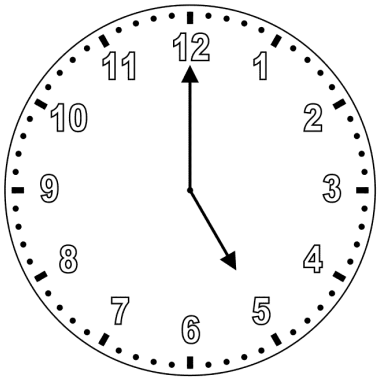

5:00

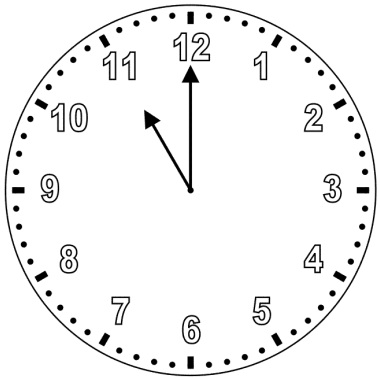

11:00

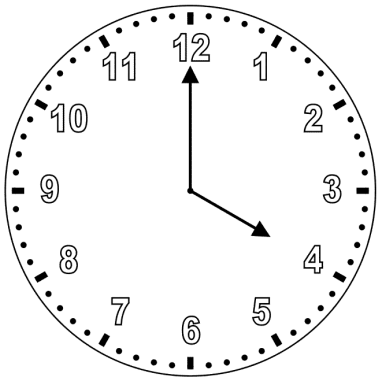

16:00

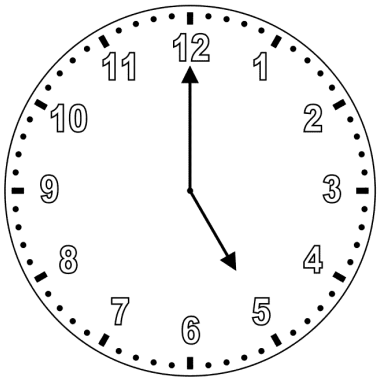

17:00

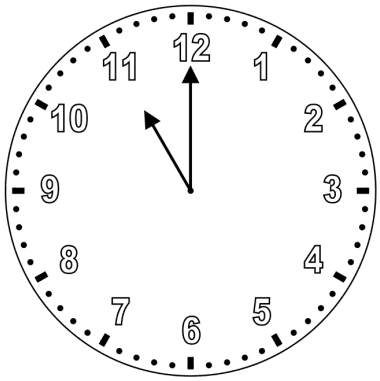

23:00

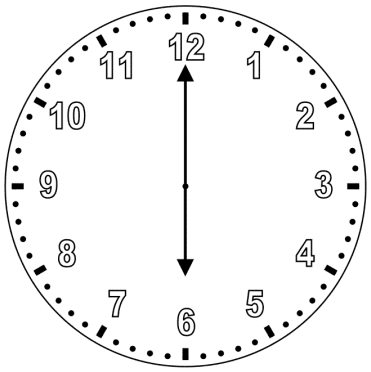

6:00

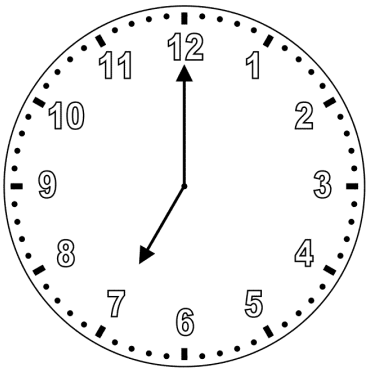

7:00

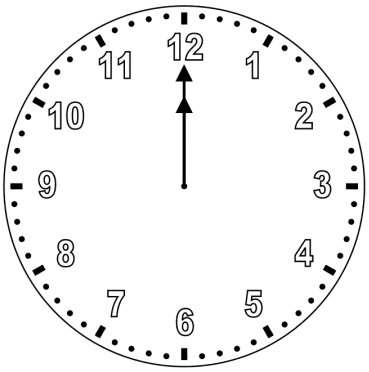

12:00

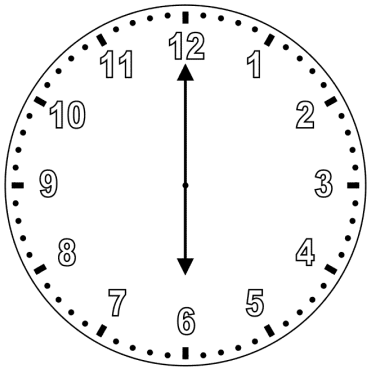

18:00

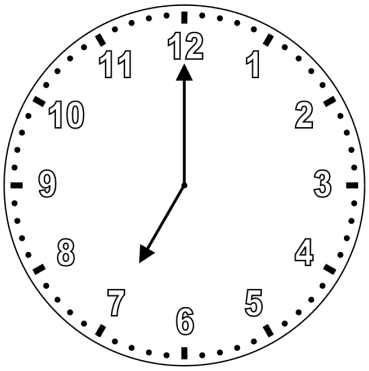

19:00

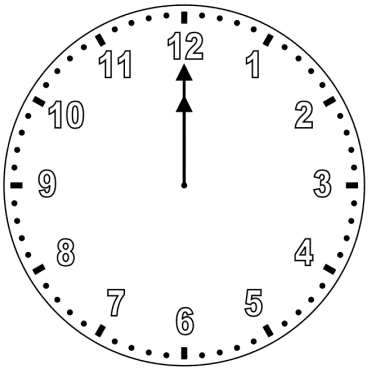

0:00

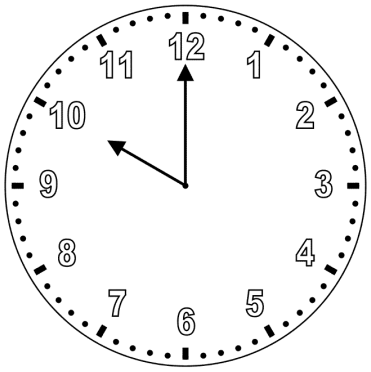

22:00

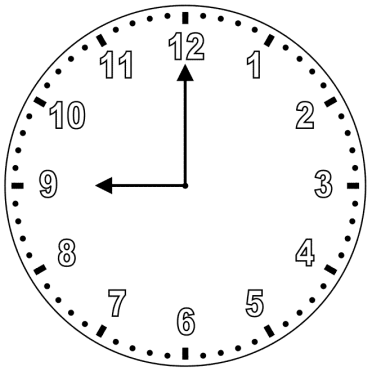

21:00

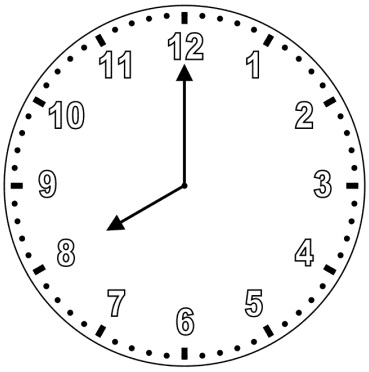

20:00

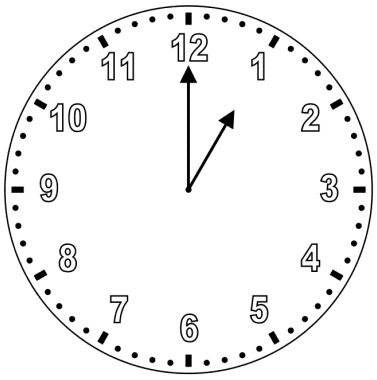

1:00

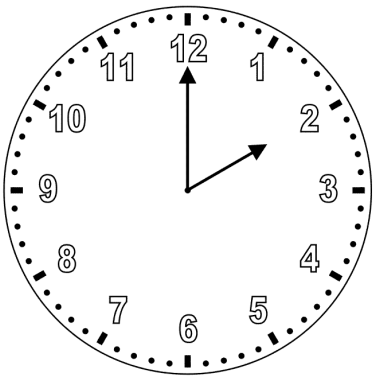

2:00

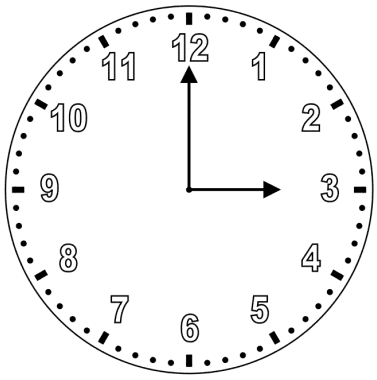

3:00

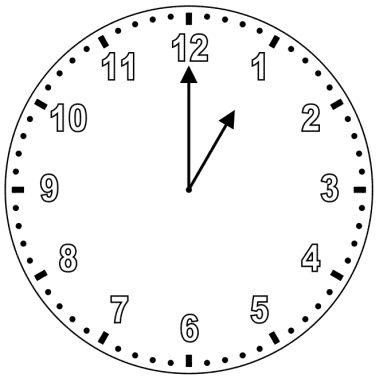

13:00

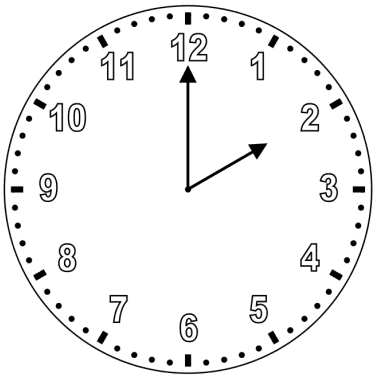

14:00

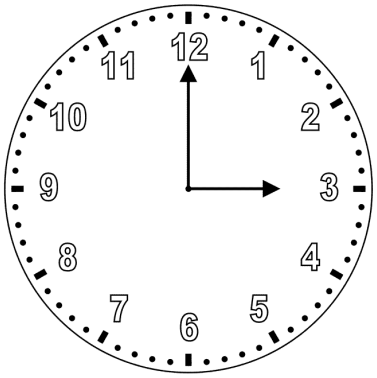

15:00

LA MISURA DEL TEMPO
L'OROLOGIO

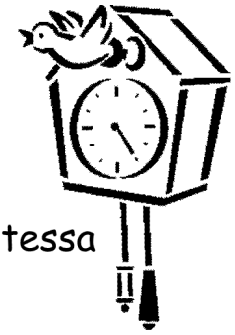

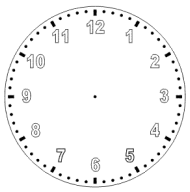

Disegna le lancette in modo che ciascun orologio indichi la stessa ora dell'orologio digitale.

2:40

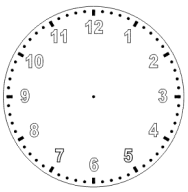

15:05

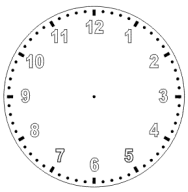

5:15

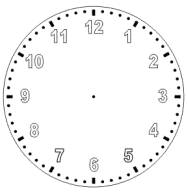

14:25

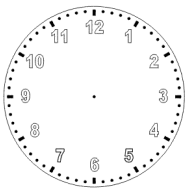

7:10

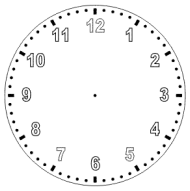

18:50

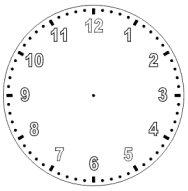

22:45

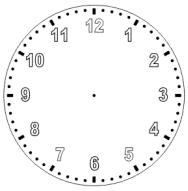

13:20

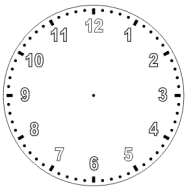

4:55

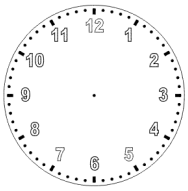

0:30

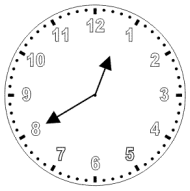

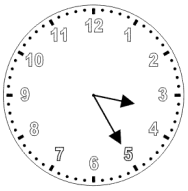

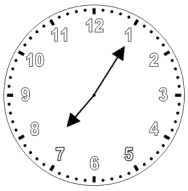

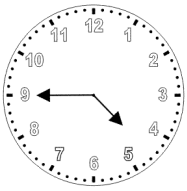

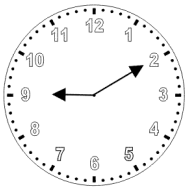

Scrivi che ora è sugli orologi digitali osservando le lancette.
Questi orologi segnano l'ora dopo la mezzanotte.

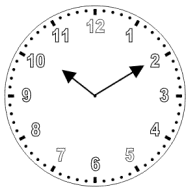

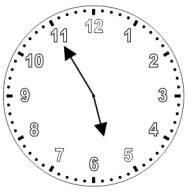

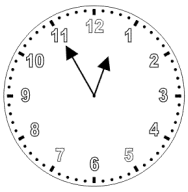

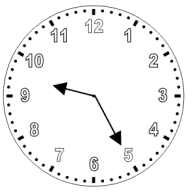

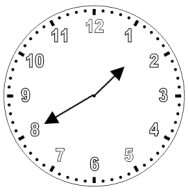

Scrivi che ora è sugli orologi digitali osservando le lancette.
Questi orologi segnano l'ora dopo mezzogiorno.

LA MISURA DEL TEMPO
L'OROLOGIO

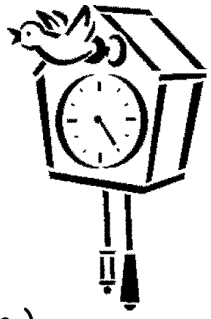

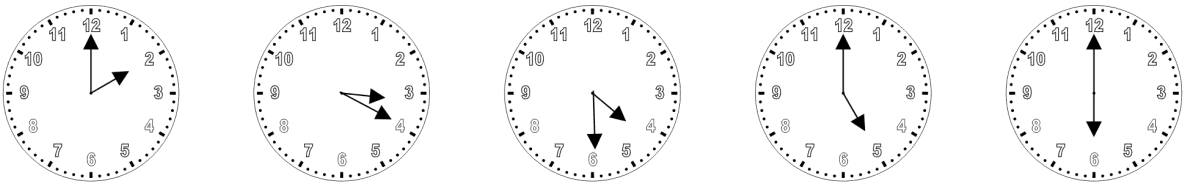

Immagina che l'ora segnata sia prima di mezzogiorno (antimeridiana a. m.) così scrivila nella prima riga e poi che sempre la stessa ora sia dopo mezzogiorno (pomeridiana p. m.) e scrivila nella seconda riga.

a. m. prima di mezzogiorno					
p. m. dopo mezzogiorno					

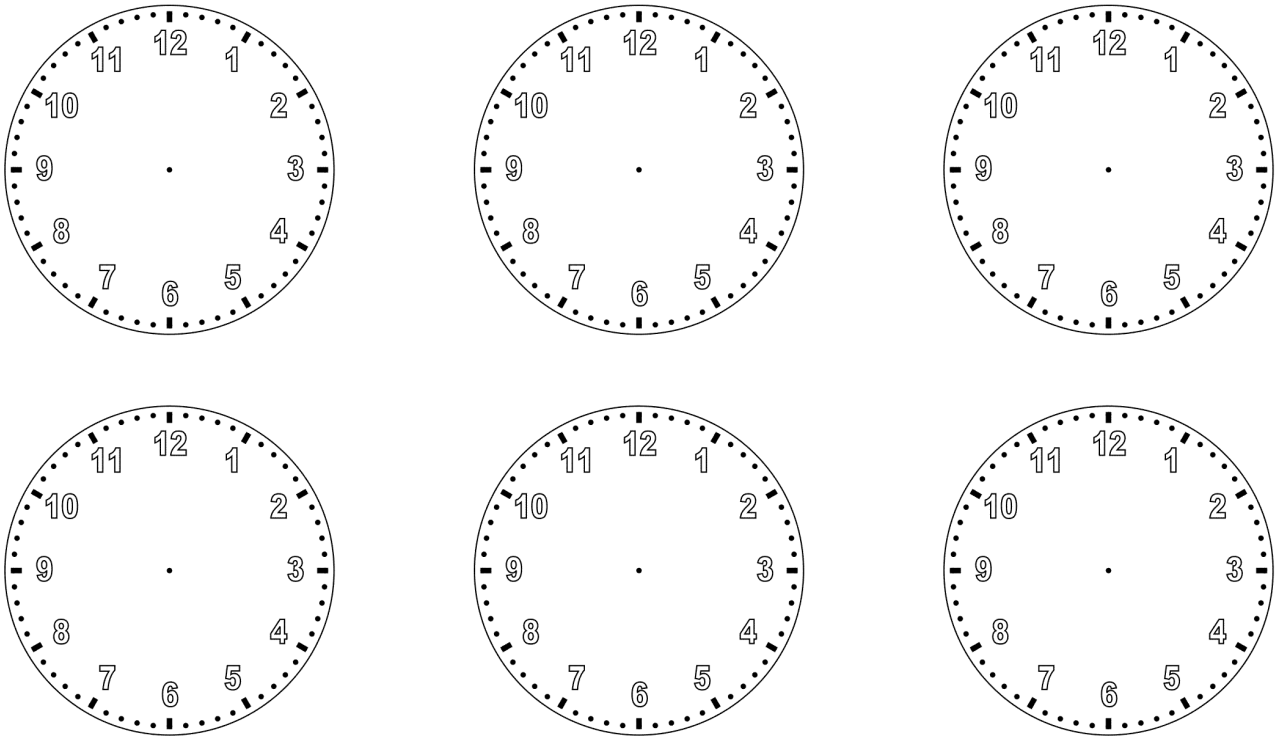

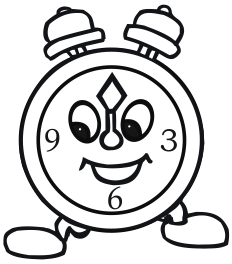

E ora ritaglia gli orologi e divertiti a disegnare le lancette e a dire che ore sono .

LEGGO L'OROLOGIO

Che ore sono?

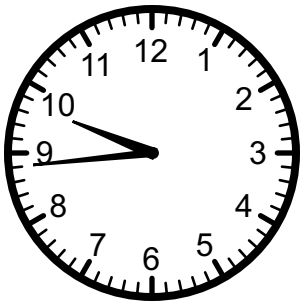

_____

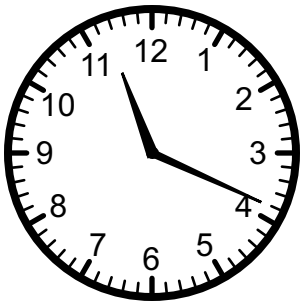

_____

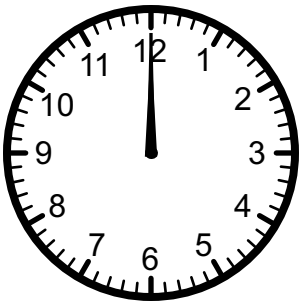

_____

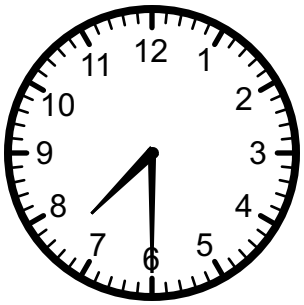

_____

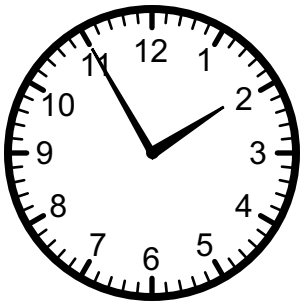

_____

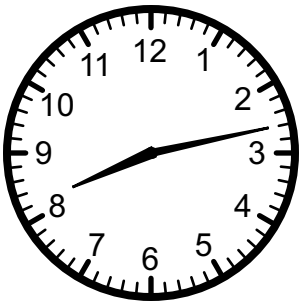

_____

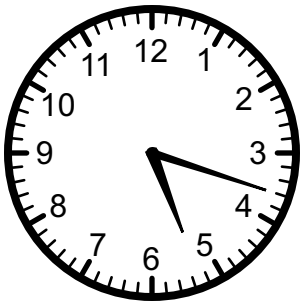

_____

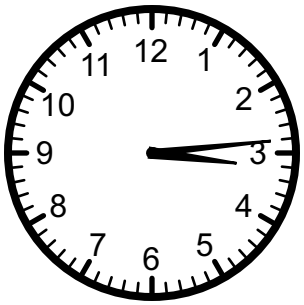

_____

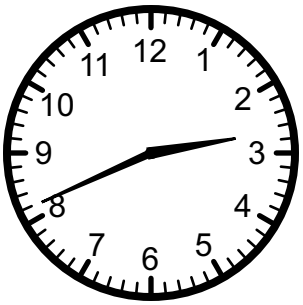

_____

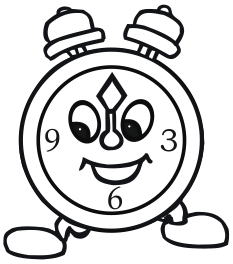

LEGGO L'OROLOGIO

Che ore sono?

SOLUZIONI

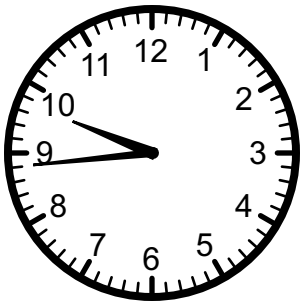

9:44

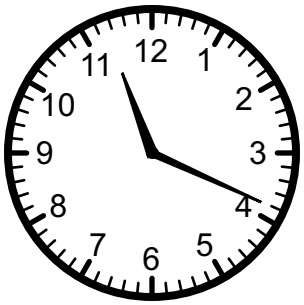

11:19

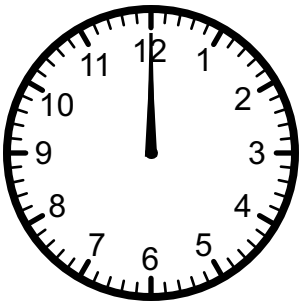

12:00

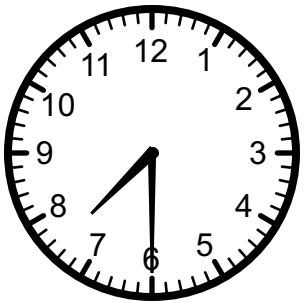

7:30

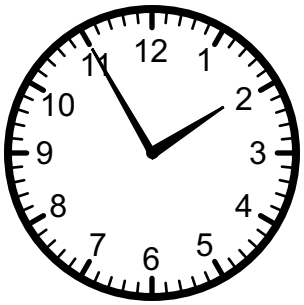

1:55

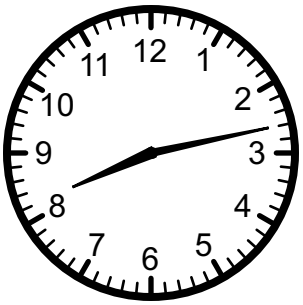

8:13

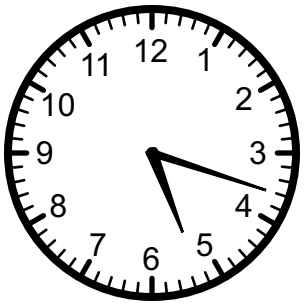

5:18

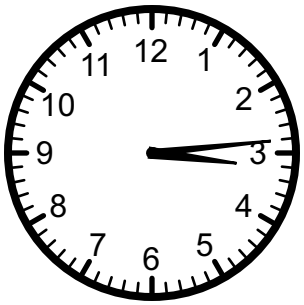

3:14

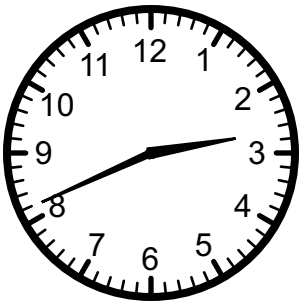

2:41

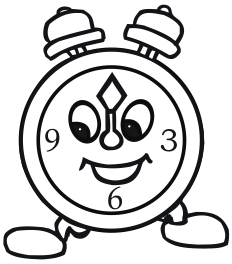

LEGGO L'OROLOGIO

Che ore sono?

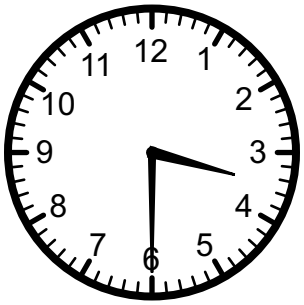

_____

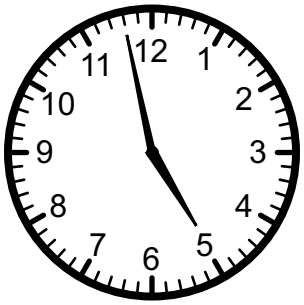

_____

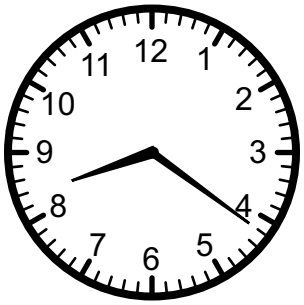

_____

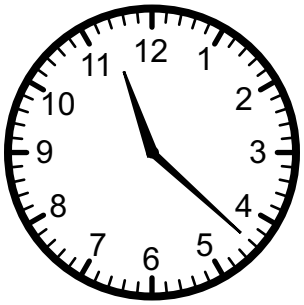

_____

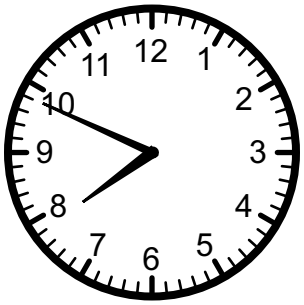

_____

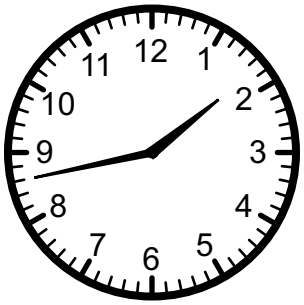

_____

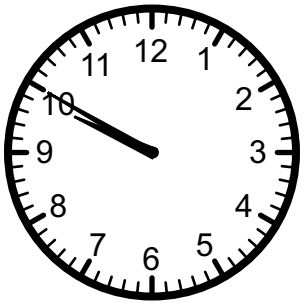

_____

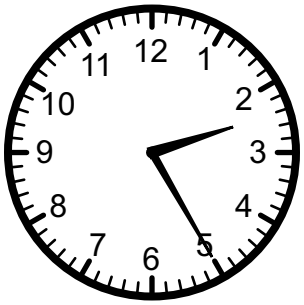

_____

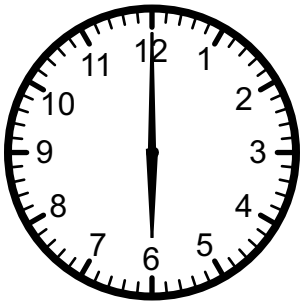

_____

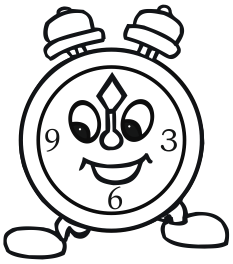

LEGGO L'OROLOGIO

Che ore sono?

SOLUZIONI

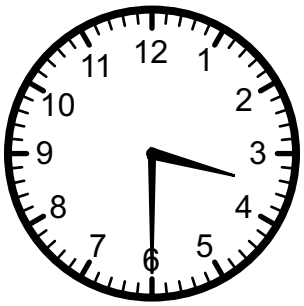

3:30

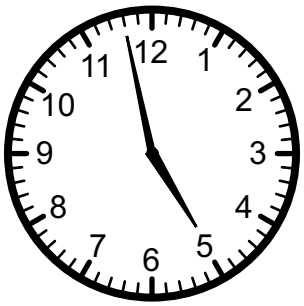

4:58

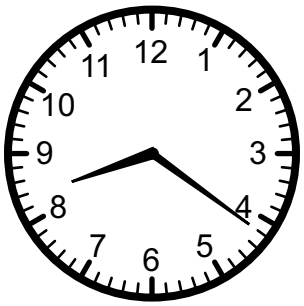

8:21

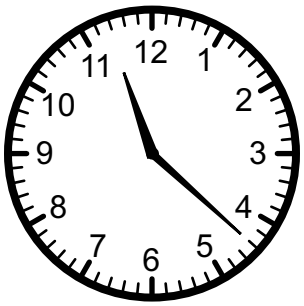

11:22

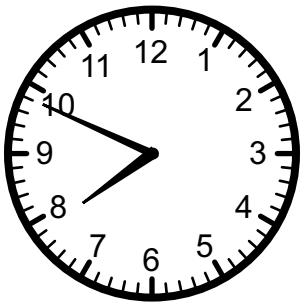

7:49

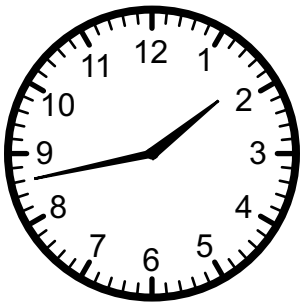

1:43

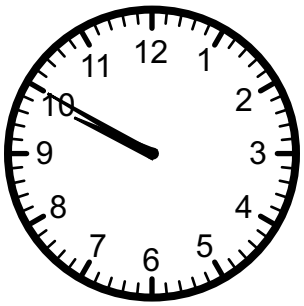

9:50

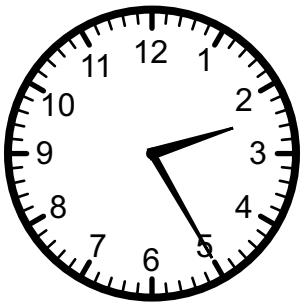

2:25

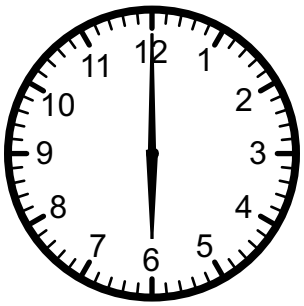

6:00

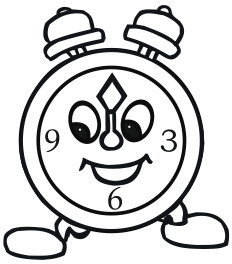

LEGGO L'OROLOGIO

Che ore sono?

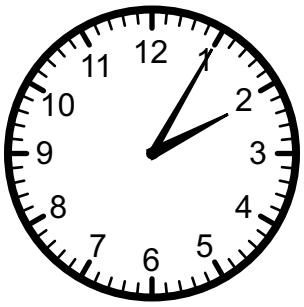

_____

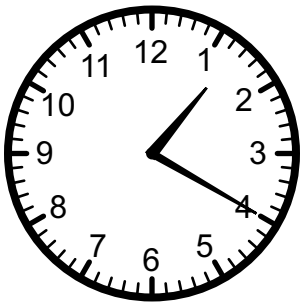

_____

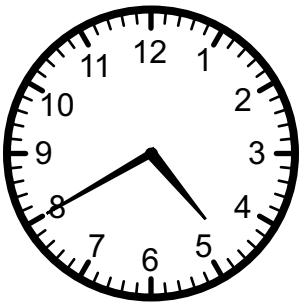

_____

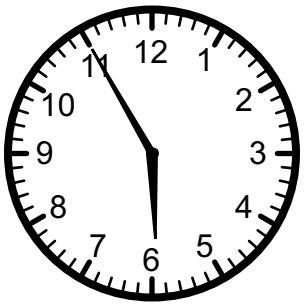

_____

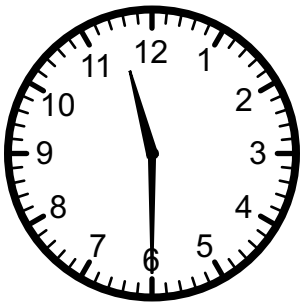

_____

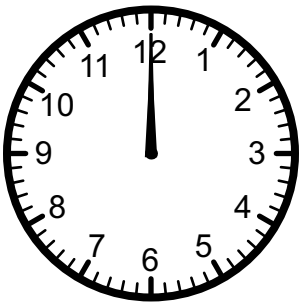

_____

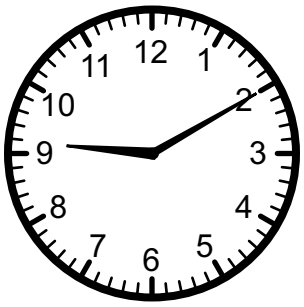

_____

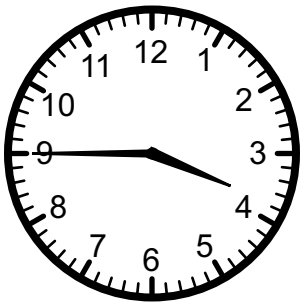

_____

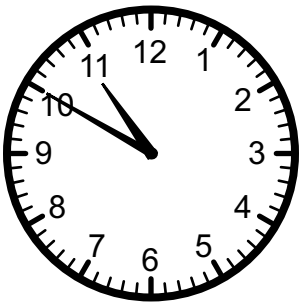

_____

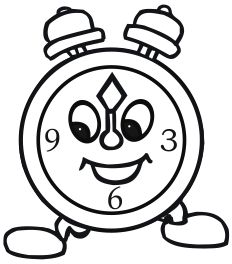

LEGGO L'OROLOGIO

Che ore sono?

SOLUZIONI

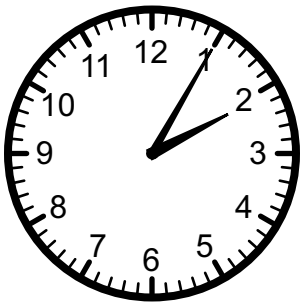

2:05

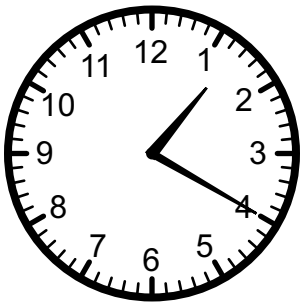

1:20

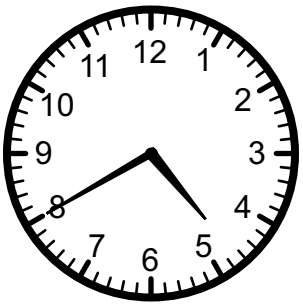

4:40

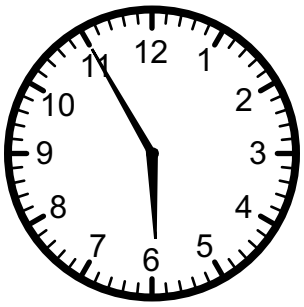

5:55

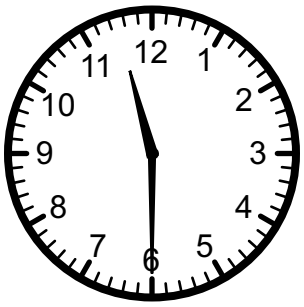

11:30

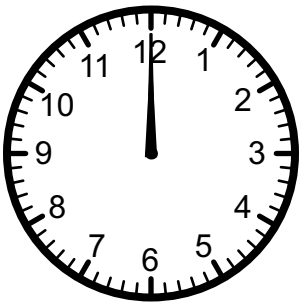

12:00

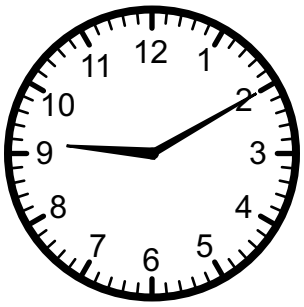

9:10

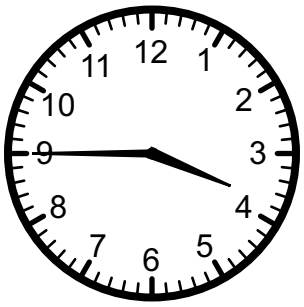

3:45

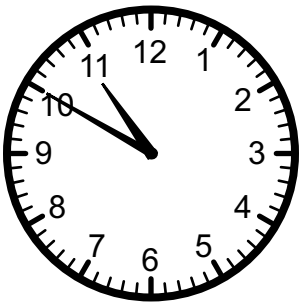

10:50

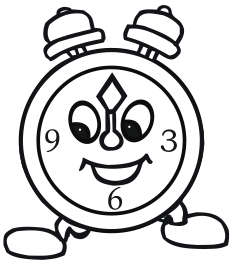

LEGGO L'OROLOGIO

Che ore sono?

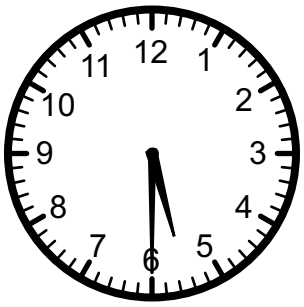

_____

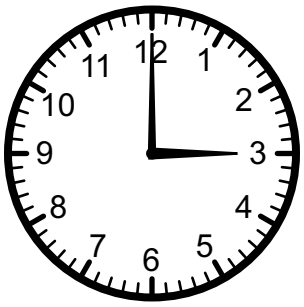

_____

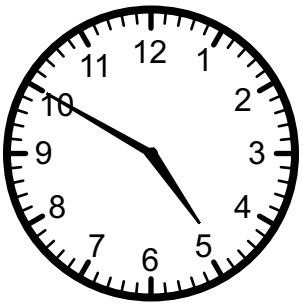

_____

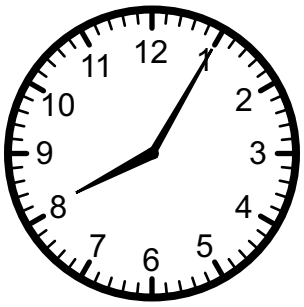

_____

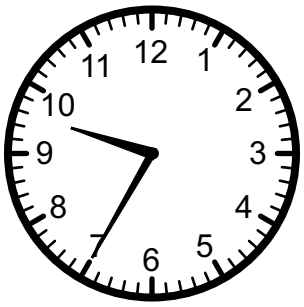

_____

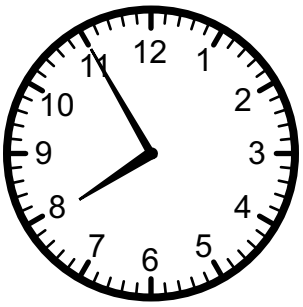

_____

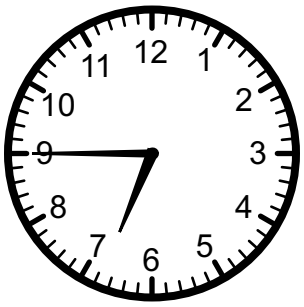

_____

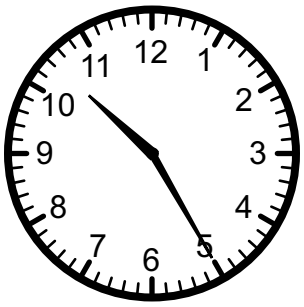

_____

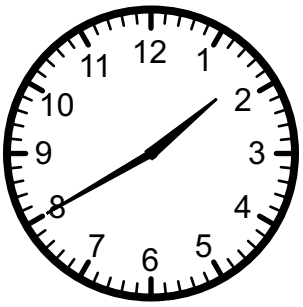

_____

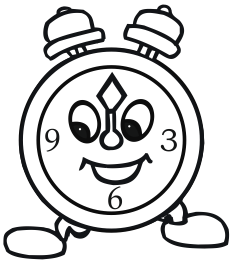

LEGGO L'OROLOGIO

Che ore sono?

SOLUZIONI

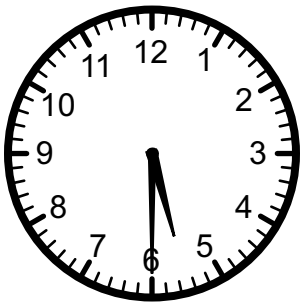

5:30

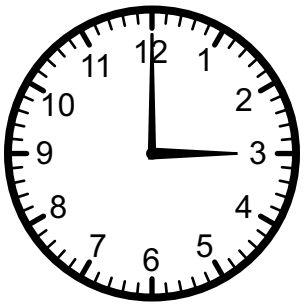

3:00

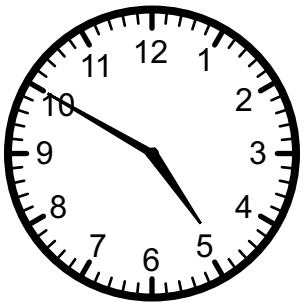

4:50

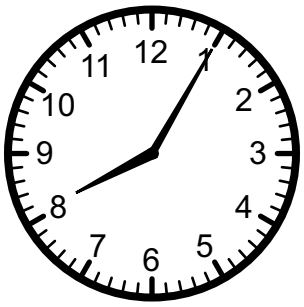

8:05

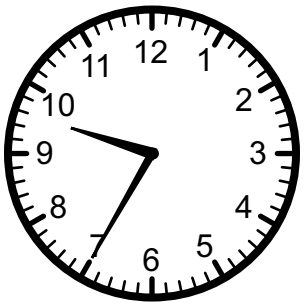

9:35

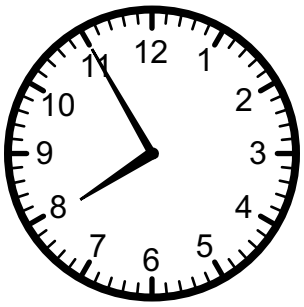

7:55

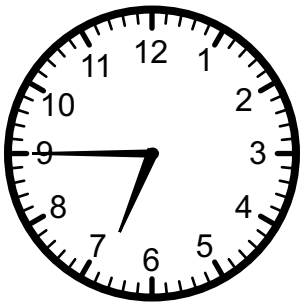

6:45

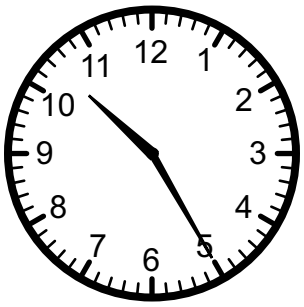

10:25

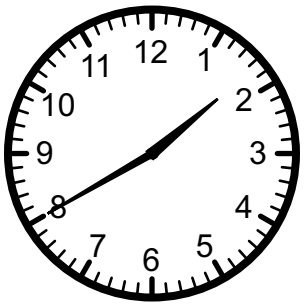

1:40

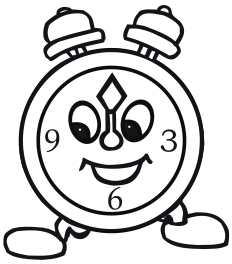

LEGGO L'OROLOGIO

Che ore sono?

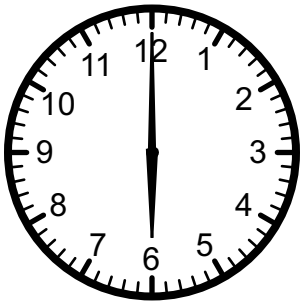

_____

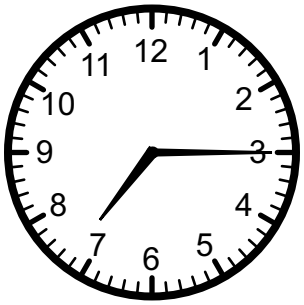

_____

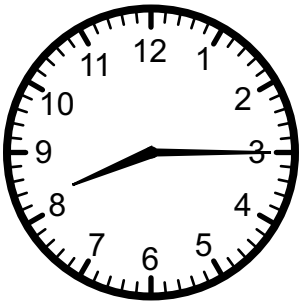

_____

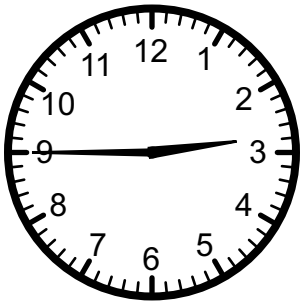

_____

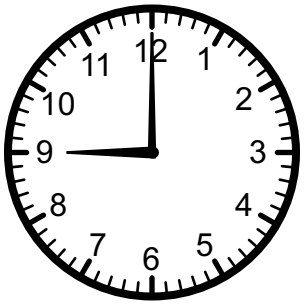

_____

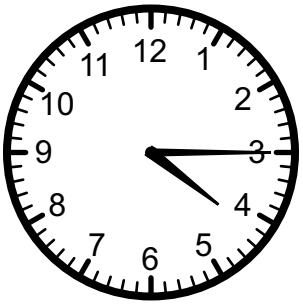

_____

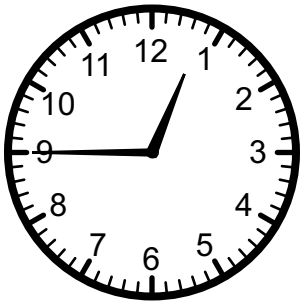

_____

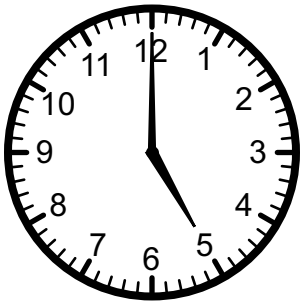

_____

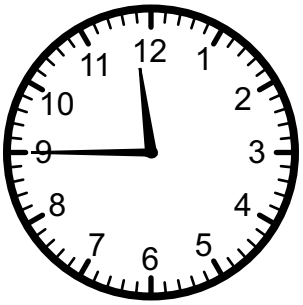

_____

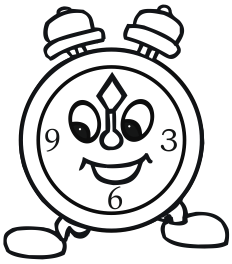

LEGGO L'OROLOGIO

Che ore sono?

SOLUZIONI

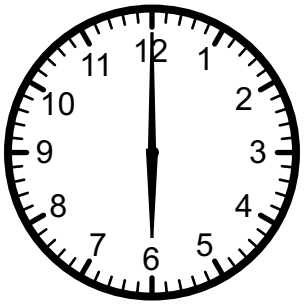

6:00

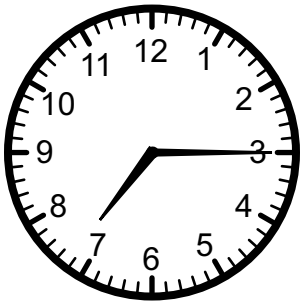

7:15

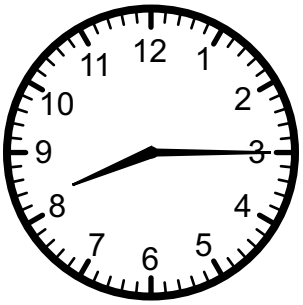

8:15

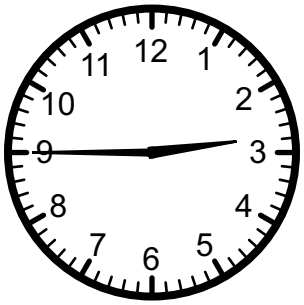

2:45

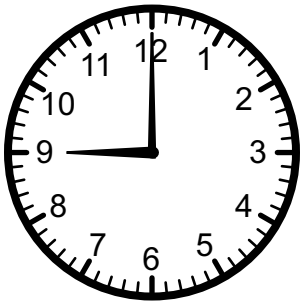

9:00

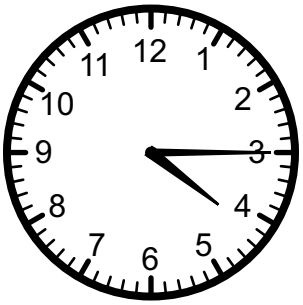

4:15

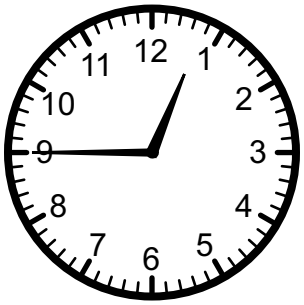

12:45

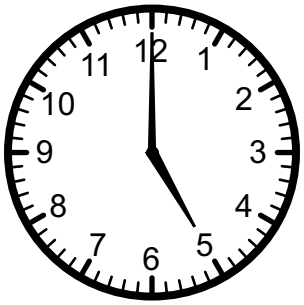

5:00

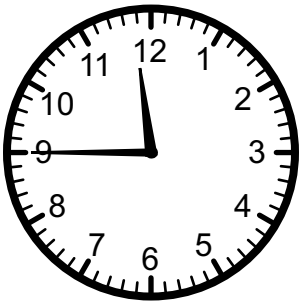

11:45

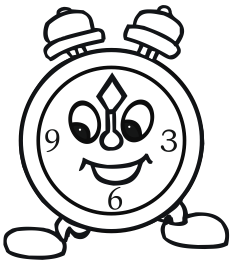

LEGGO L'OROLOGIO

Che ore sono?

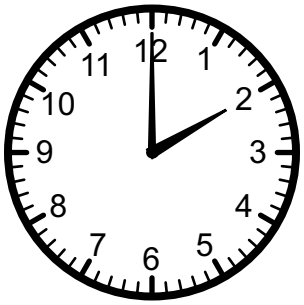

_____

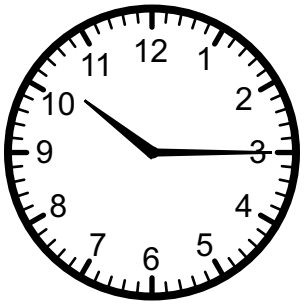

_____

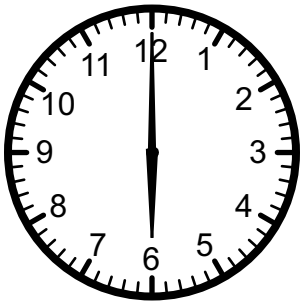

_____

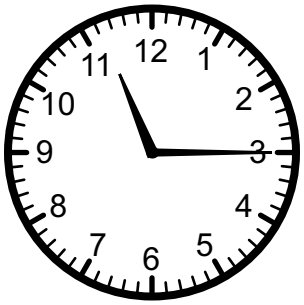

_____

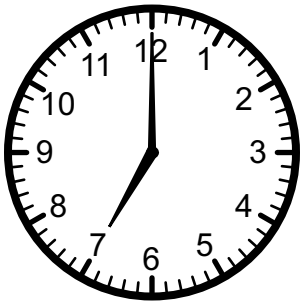

_____

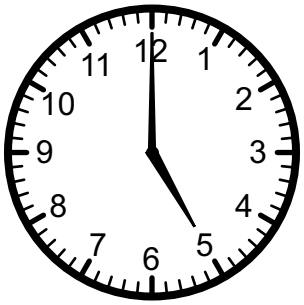

_____

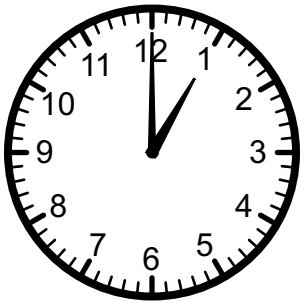

_____

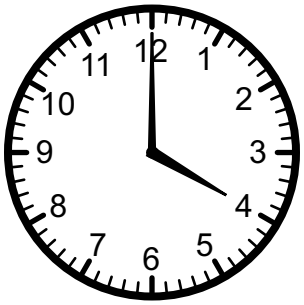

_____

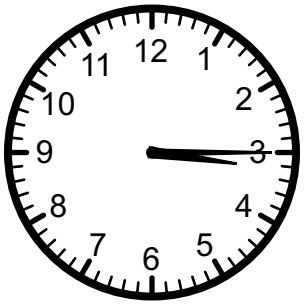

_____

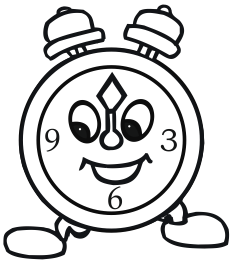

LEGGO L'OROLOGIO

Che ore sono?

SOLUZIONI

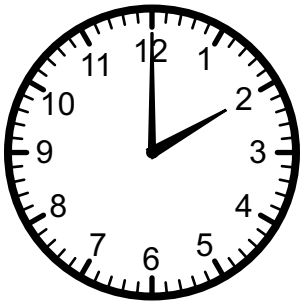

2:00

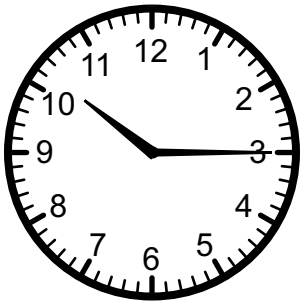

10:15

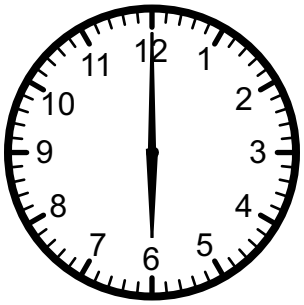

6:00

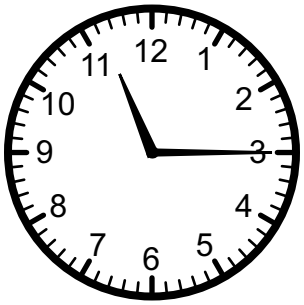

11:15

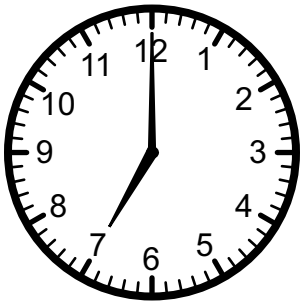

7:00

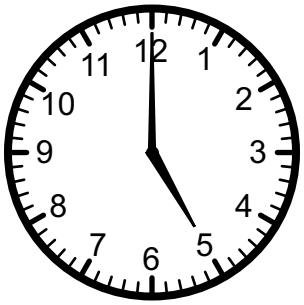

5:00

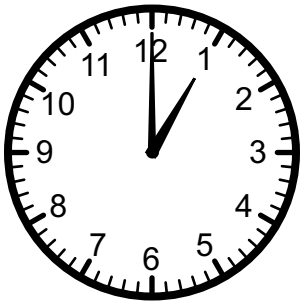

1:00

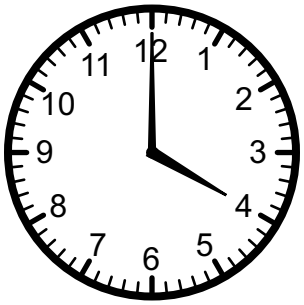

4:00

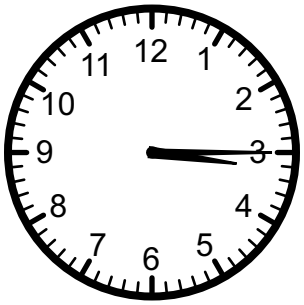

3:15

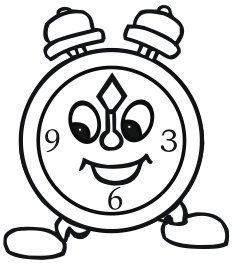

LEGGO L'OROLOGIO

Che ore sono?

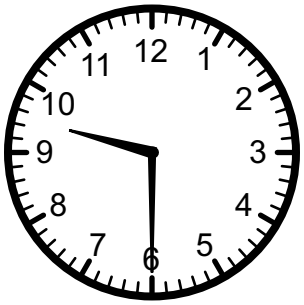

_____

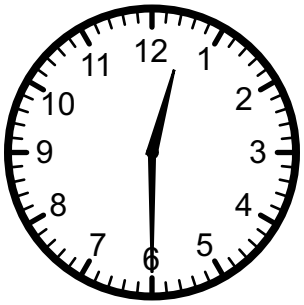

_____

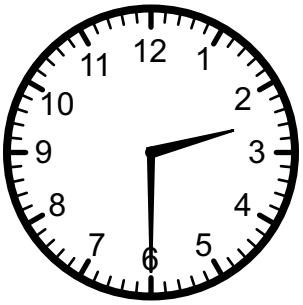

_____

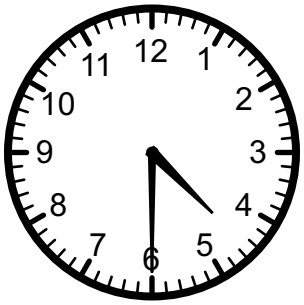

_____

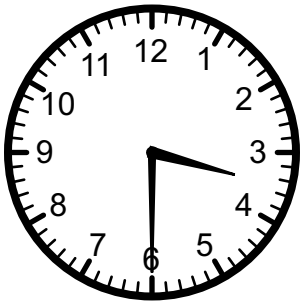

_____

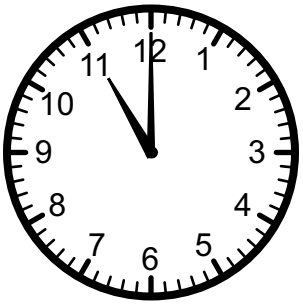

_____

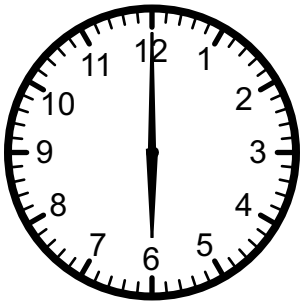

_____

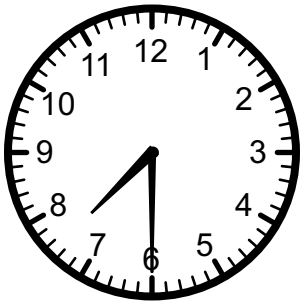

_____

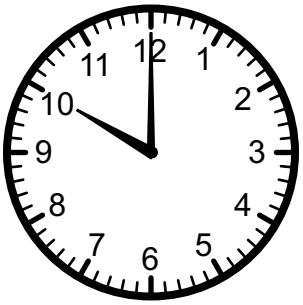

_____

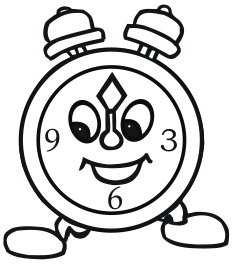

LEGGO L'OROLOGIO

Che ore sono?

SOLUZIONI

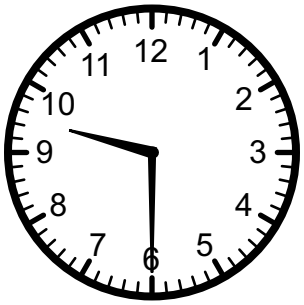

9:30

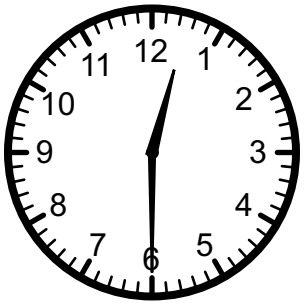

12:30

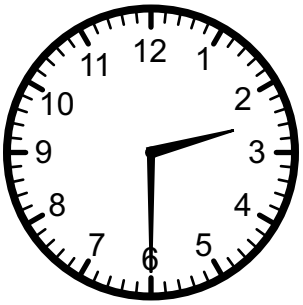

2:30

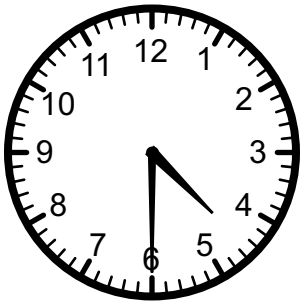

4:30

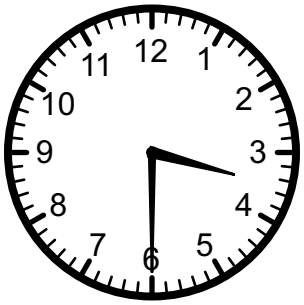

3:30

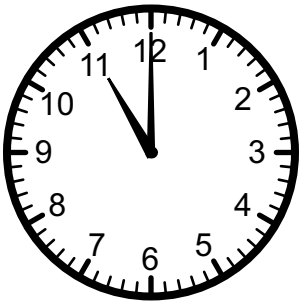

11:00

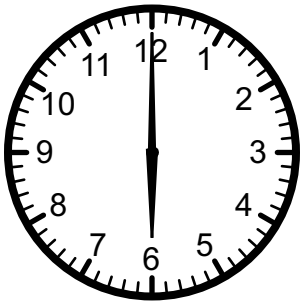

6:00

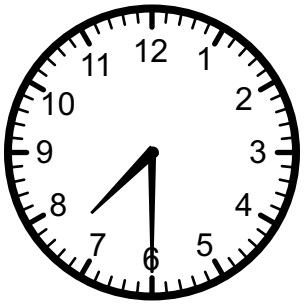

7:30

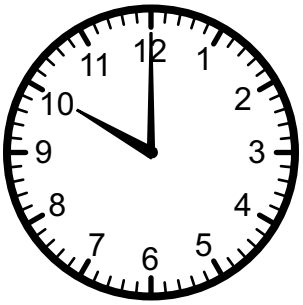

10:00

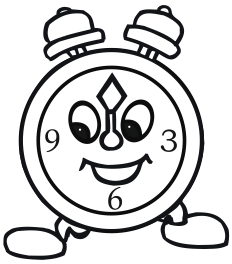

LEGGO L'OROLOGIO

Che ore sono?

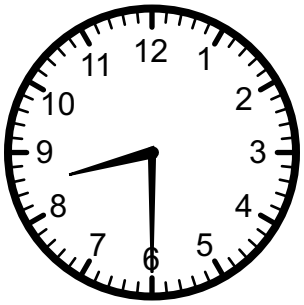

_____

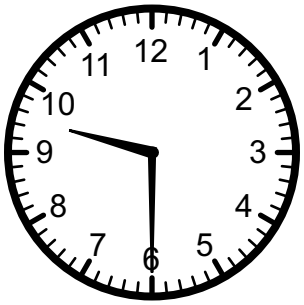

_____

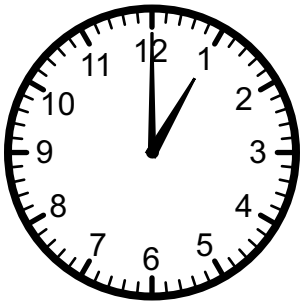

_____

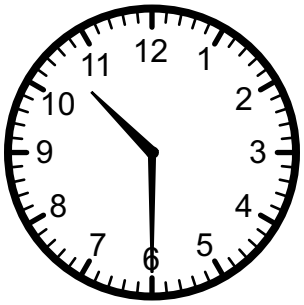

_____

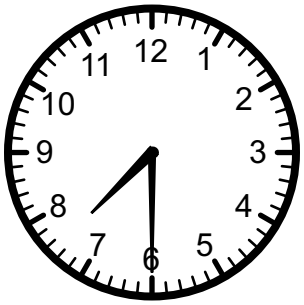

_____

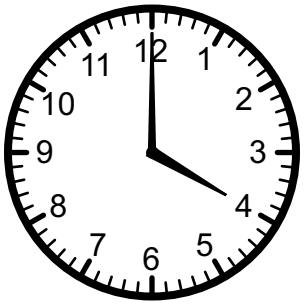

_____

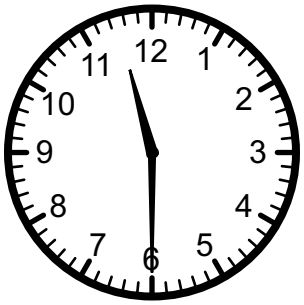

_____

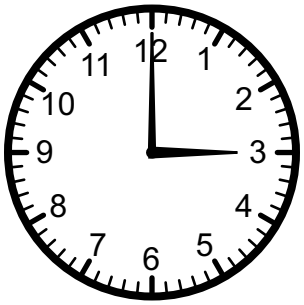

_____

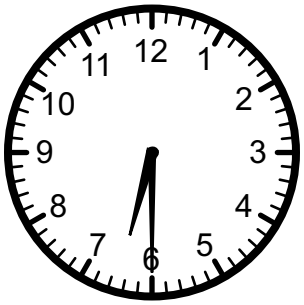

_____

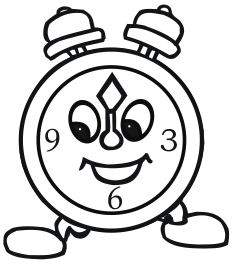

LEGGO L'OROLOGIO

Che ore sono?

SOLUZIONI

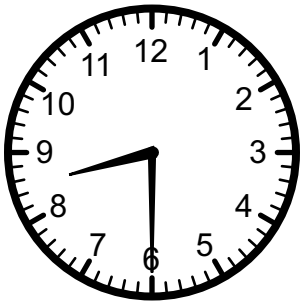

8:30

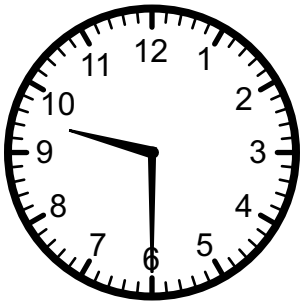

9:30

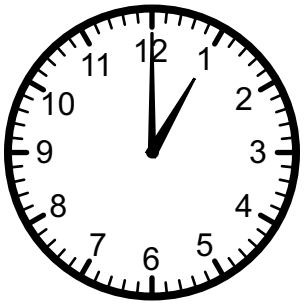

1:00

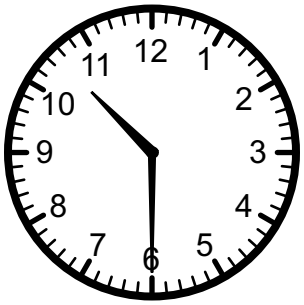

10:30

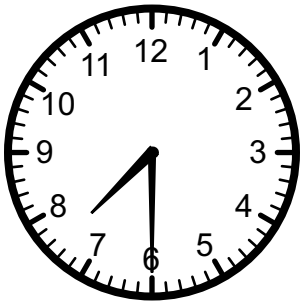

7:30

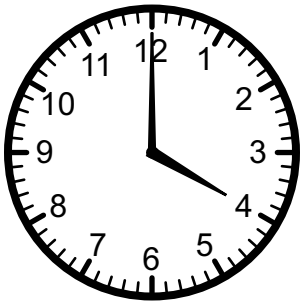

4:00

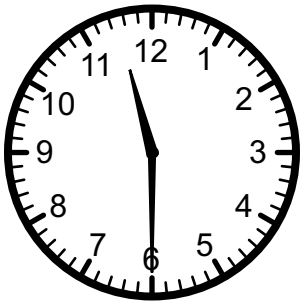

11:30

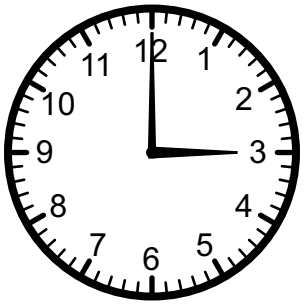

3:00

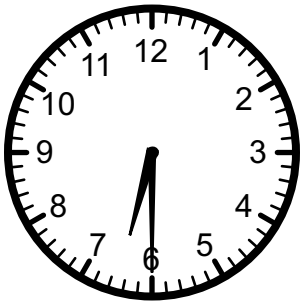

6:30

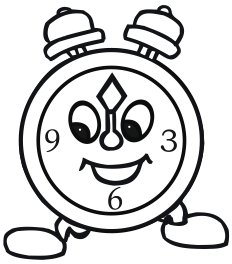

LEGGO L'OROLOGIO

Disegno le lancette

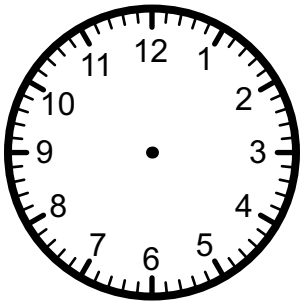

5:26

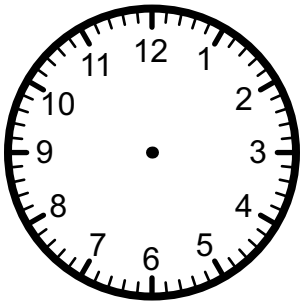

1:57

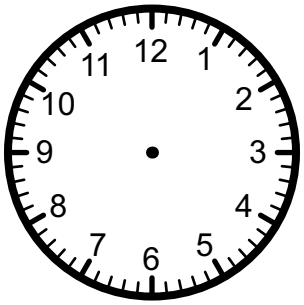

9:52

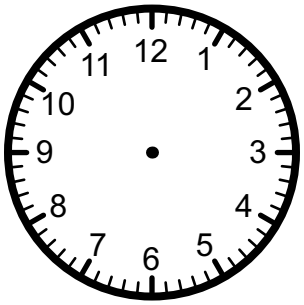

6:13

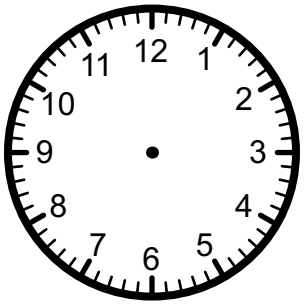

8:02

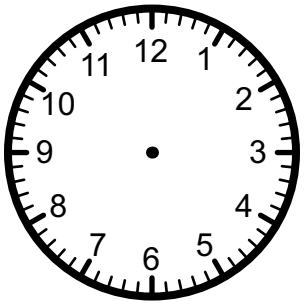

10:06

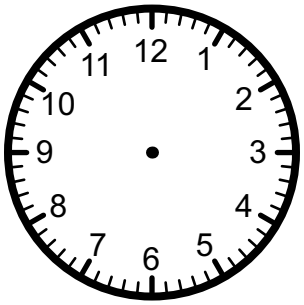

11:44

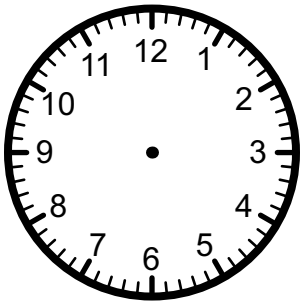

4:12

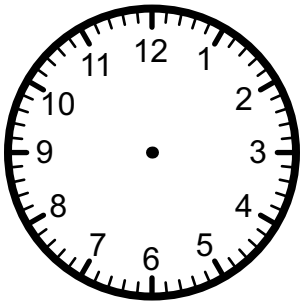

2:39

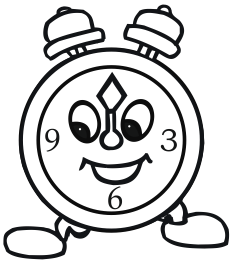

LEGGO L'OROLOGIO

Disegno le lancette

SOLUZIONI

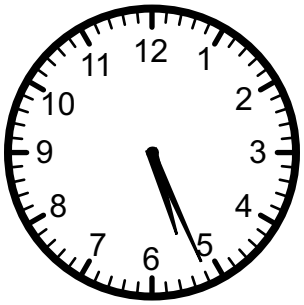

5:26

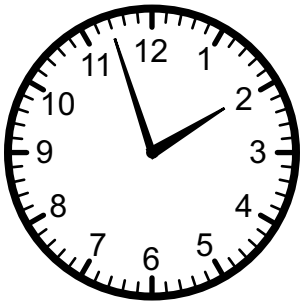

1:57

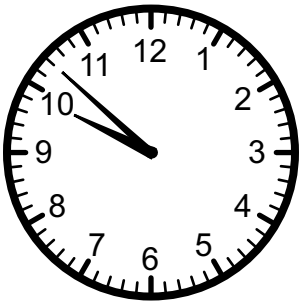

9:52

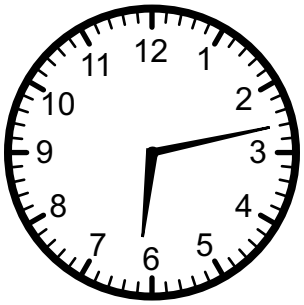

6:13

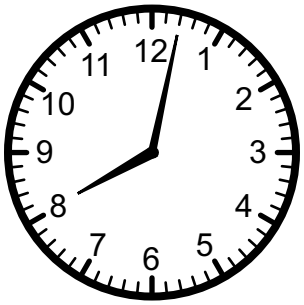

8:02

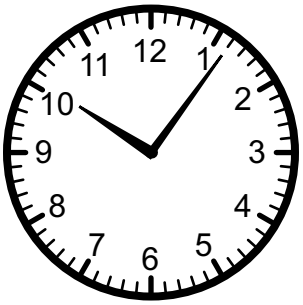

10:06

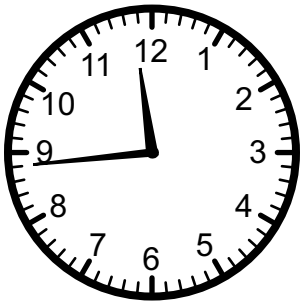

11:44

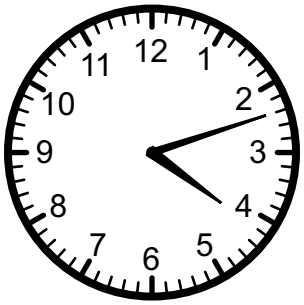

4:12

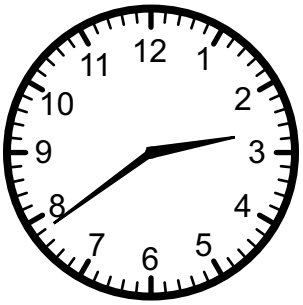

2:39

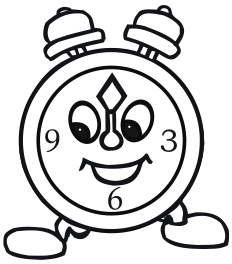

LEGGO L'OROLOGIO

Disegno le lancette

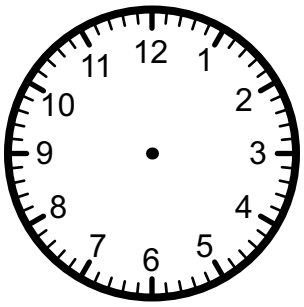

5:07

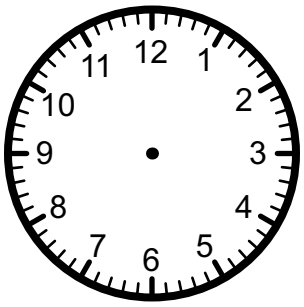

4:55

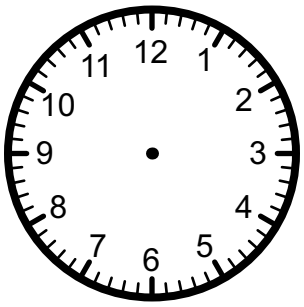

6:43

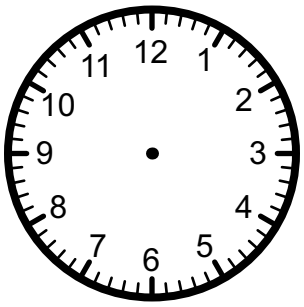

2:01

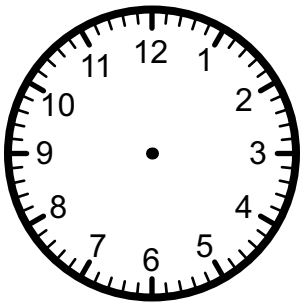

7:11

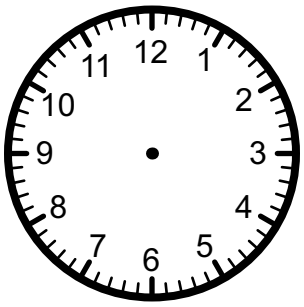

1:47

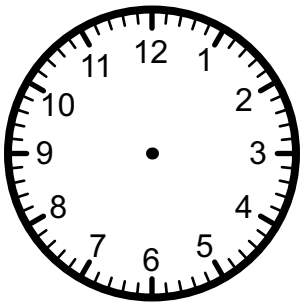

11:15

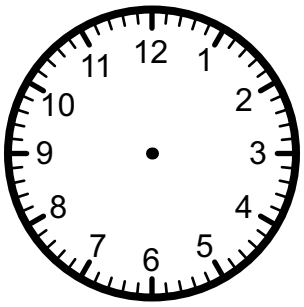

10:04

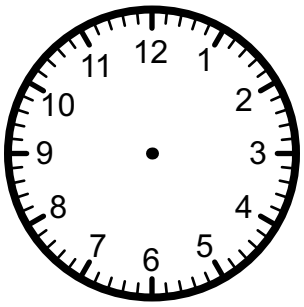

12:35

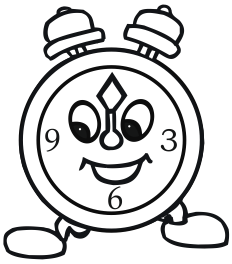

LEGGO L'OROLOGIO

Disegno le lancette

SOLUZIONI

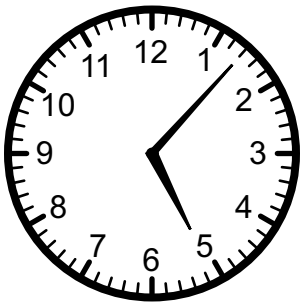

5:07

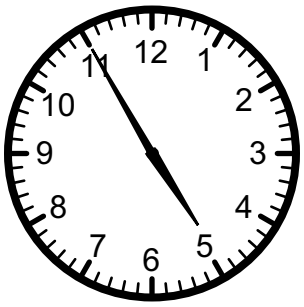

4:55

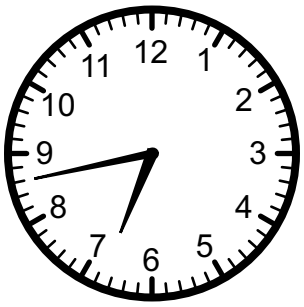

6:43

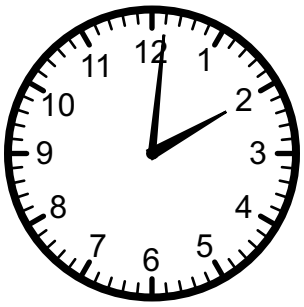

2:01

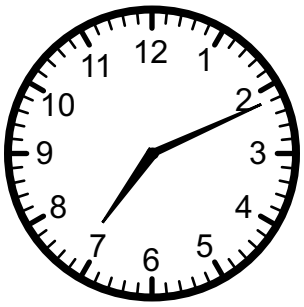

7:11

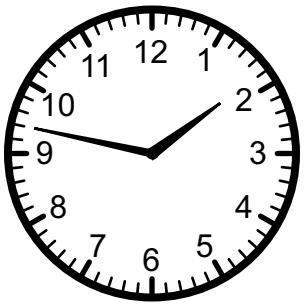

1:47

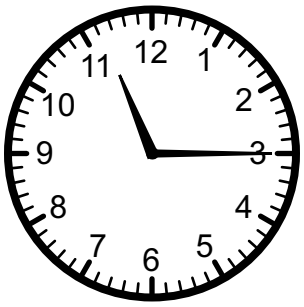

11:15

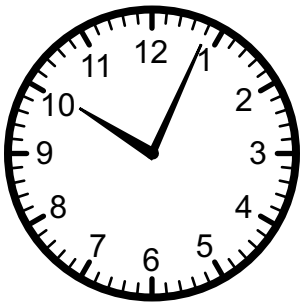

10:04

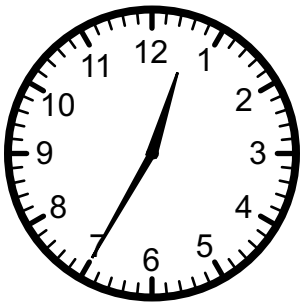

12:35

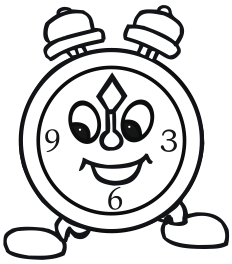

LEGGO L'OROLOGIO

Disegno le lancette

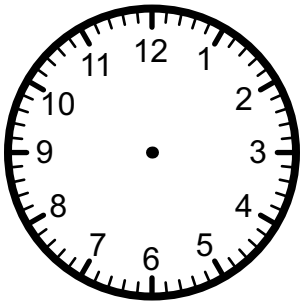

9:20

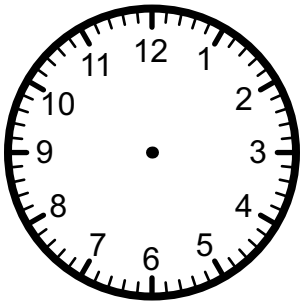

5:45

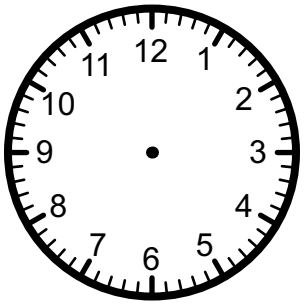

3:50

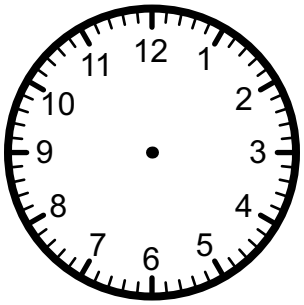

4:25

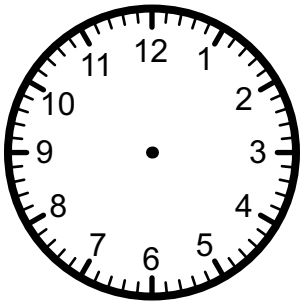

2:05

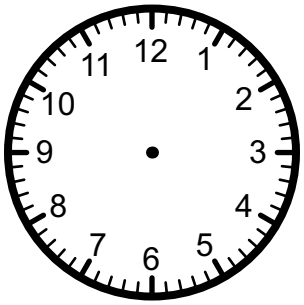

7:15

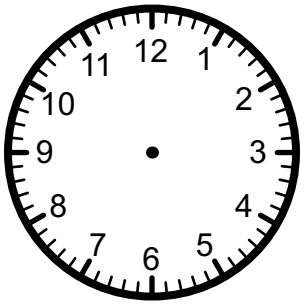

12:35

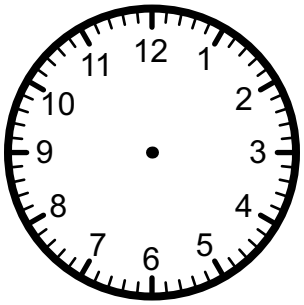

8:40

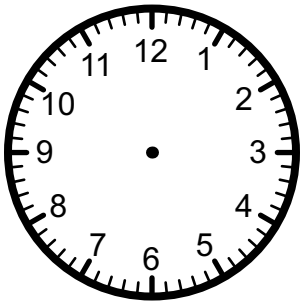

10:30

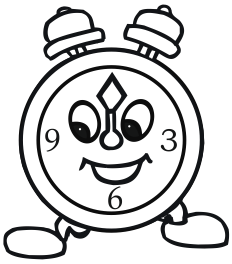

LEGGO L'OROLOGIO

Disegno le lancette

SOLUZIONI

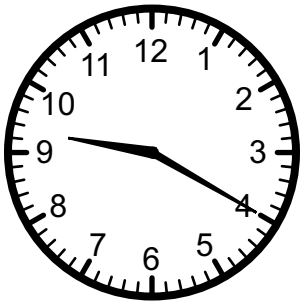

9:20

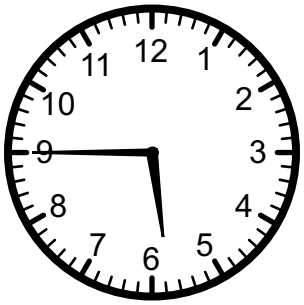

5:45

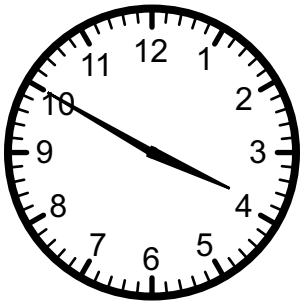

3:50

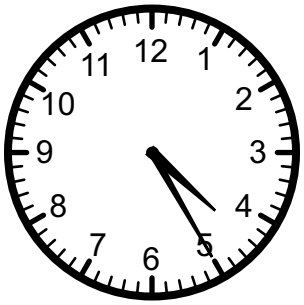

4:25

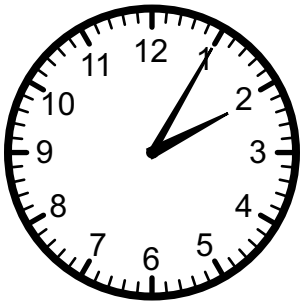

2:05

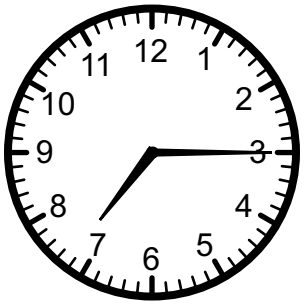

7:15

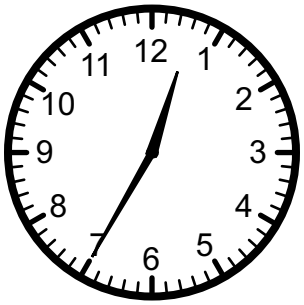

12:35

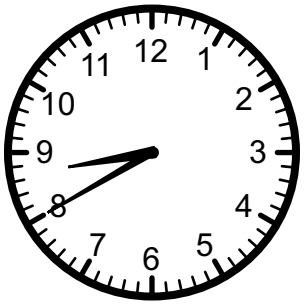

8:40

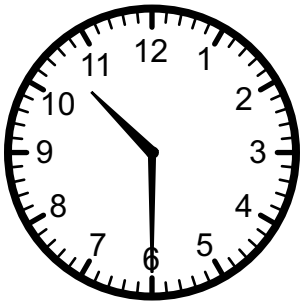

10:30

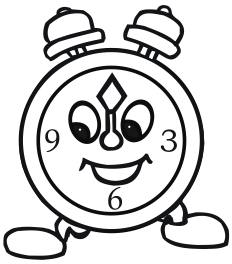

LEGGO L'OROLOGIO

Disegno le lancette

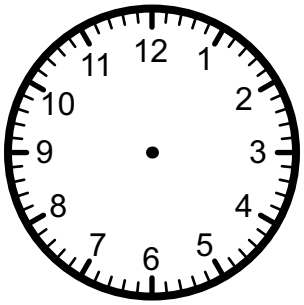

9:20

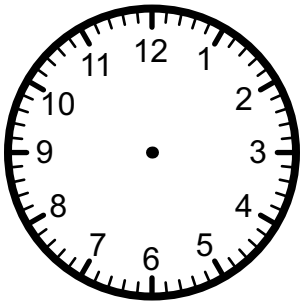

5:45

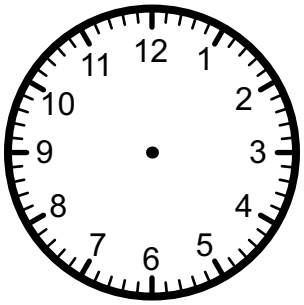

3:50

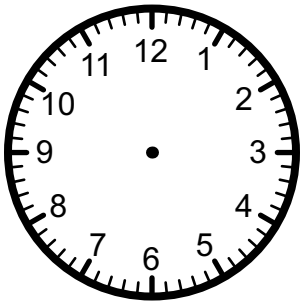

4:25

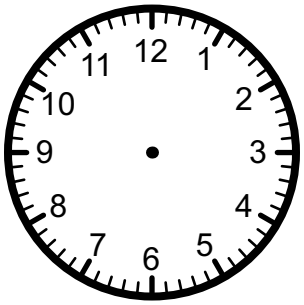

2:05

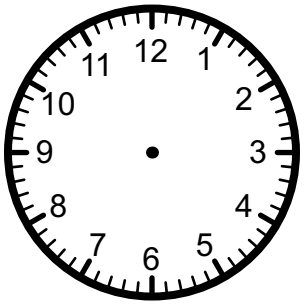

7:15

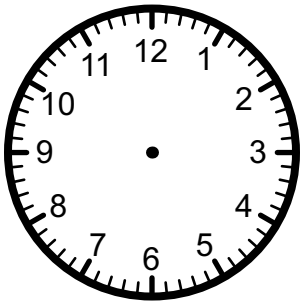

12:35

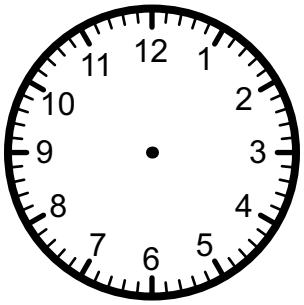

8:40

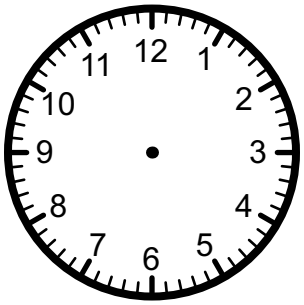

10:30

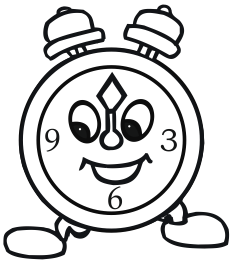

LEGGO L'OROLOGIO

Disegno le lancette

SOLUZIONI

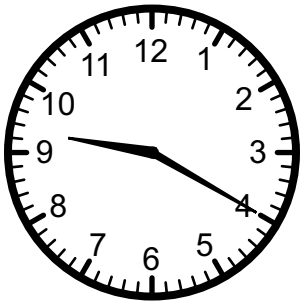

9:20

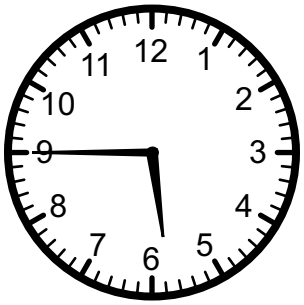

5:45

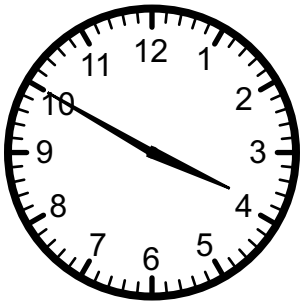

3:50

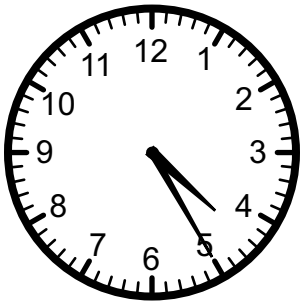

4:25

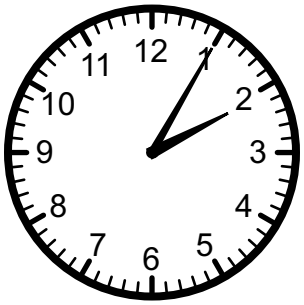

2:05

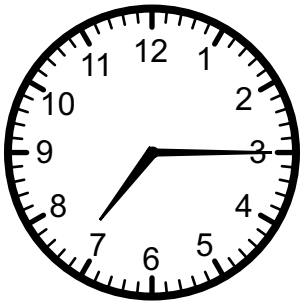

7:15

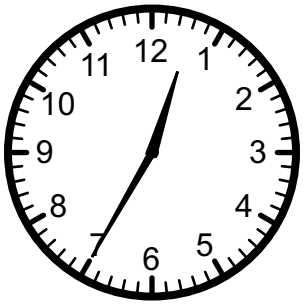

12:35

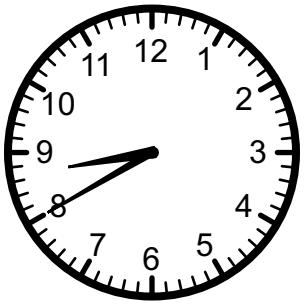

8:40

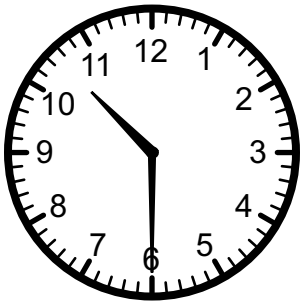

10:30

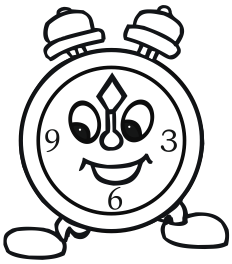

LEGGO L'OROLOGIO

Disegno le lancette

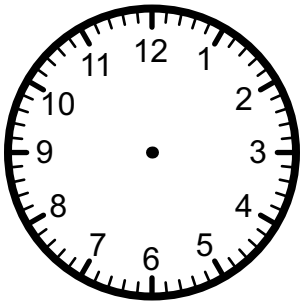

8:45

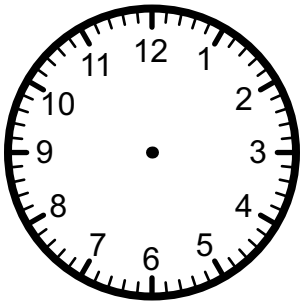

3:00

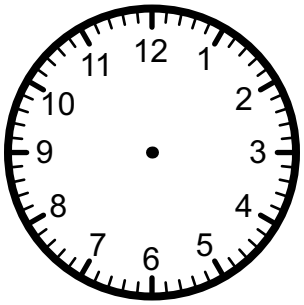

7:20

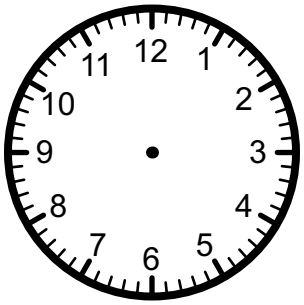

6:05

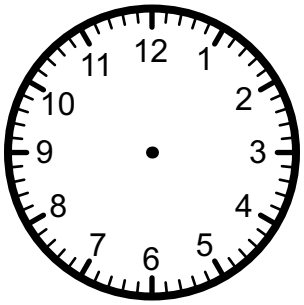

10:35

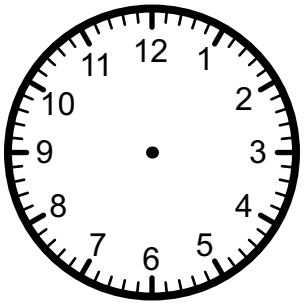

11:30

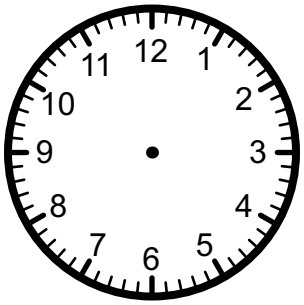

12:55

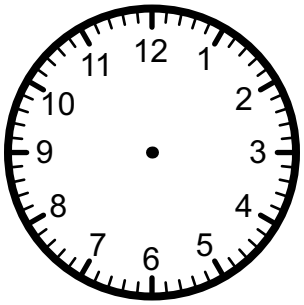

4:15

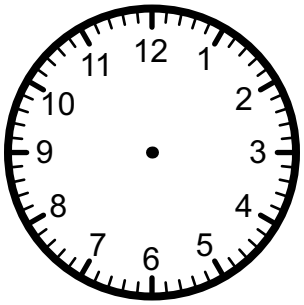

2:10

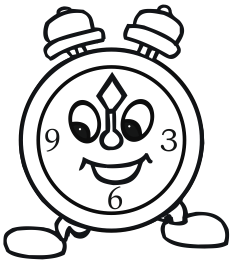

LEGGO L'OROLOGIO

Disegno le lancette

SOLUZIONI

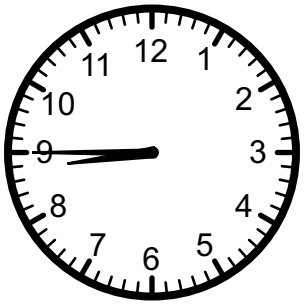

8:45

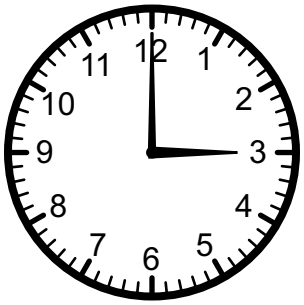

3:00

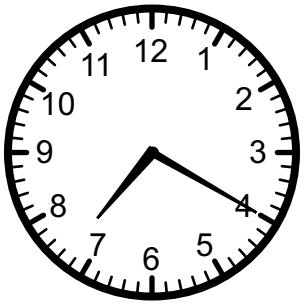

7:20

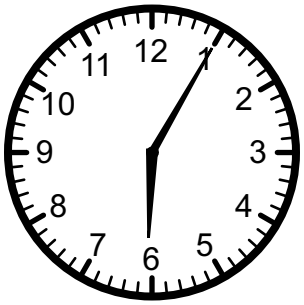

6:05

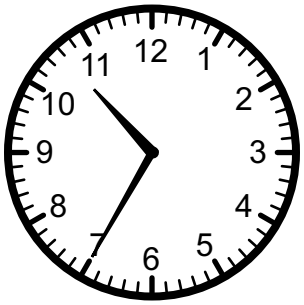

10:35

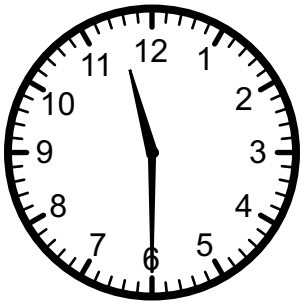

11:30

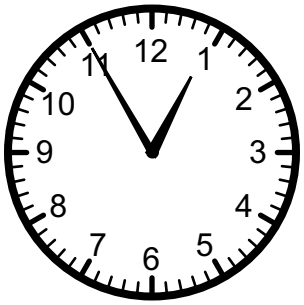

12:55

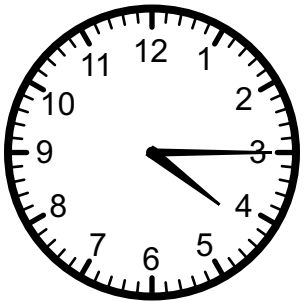

4:15

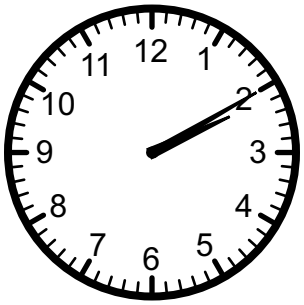

2:10

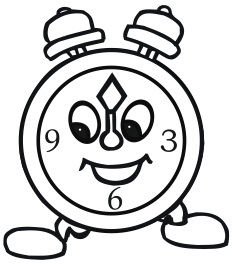

LEGGO L'OROLOGIO

Disegno le lancette

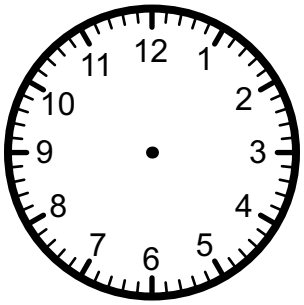

3:45

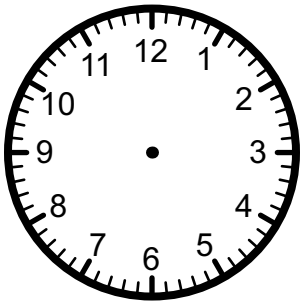

4:45

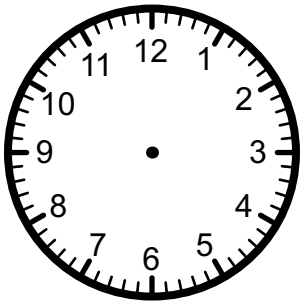

7:15

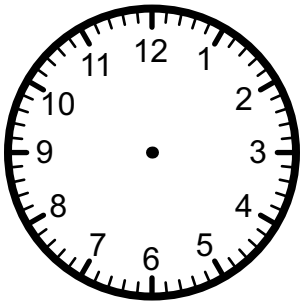

8:15

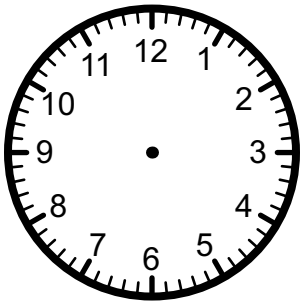

9:00

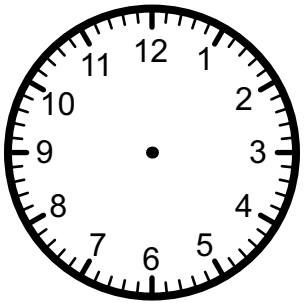

5:30

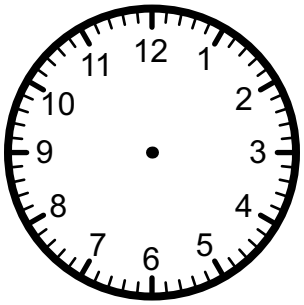

10:45

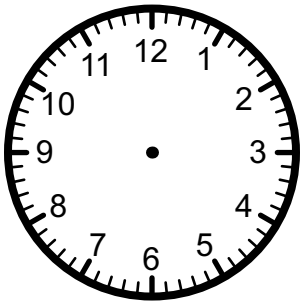

1:45

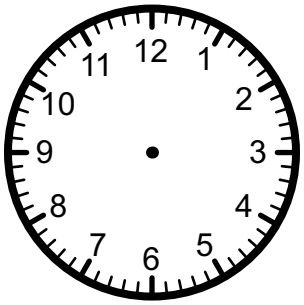

6:45

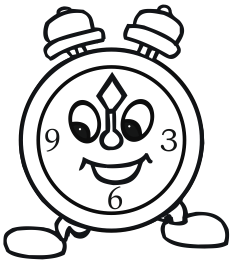

LEGGO L'OROLOGIO

Disegno le lancette

SOLUZIONI

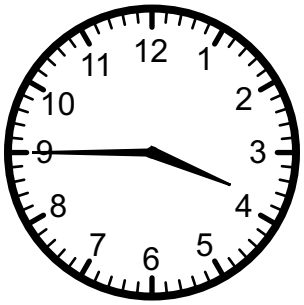

3:45

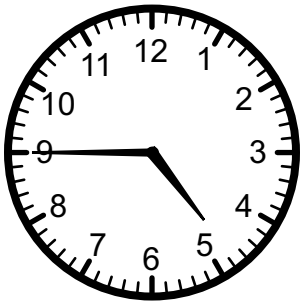

4:45

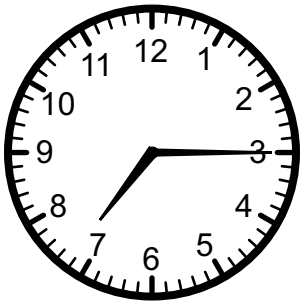

7:15

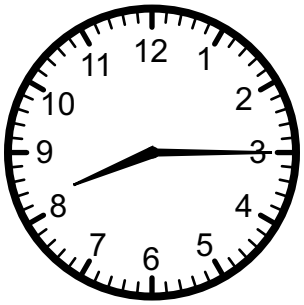

8:15

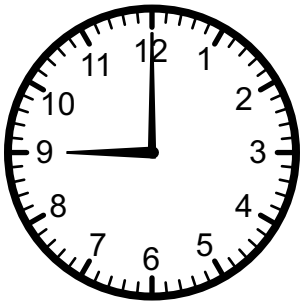

9:00

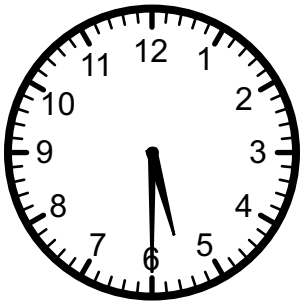

5:30

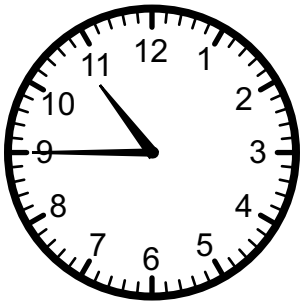

10:45

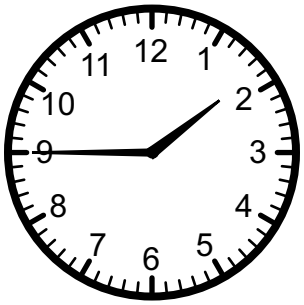

1:45

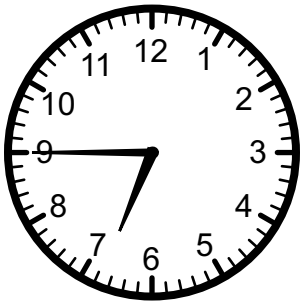

6:45

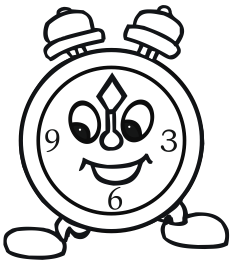

LEGGO L'OROLOGIO

Disegno le lancette

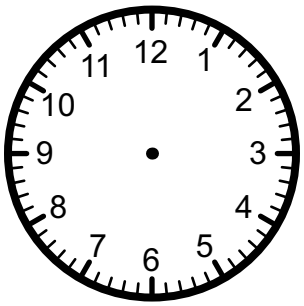

11:45

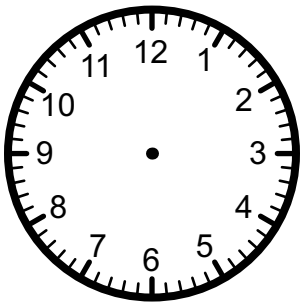

9:30

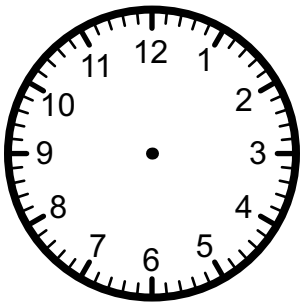

4:30

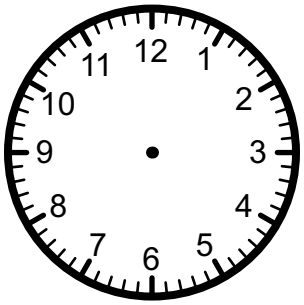

5:45

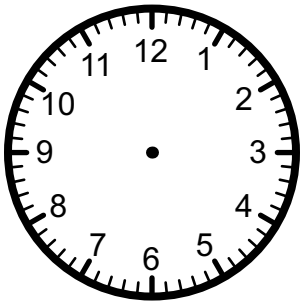

8:15

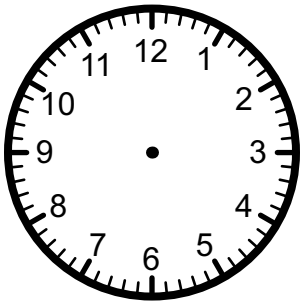

3:45

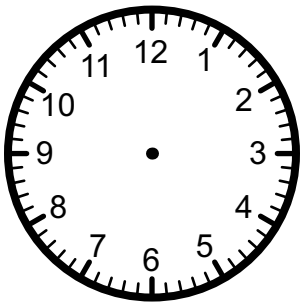

7:45

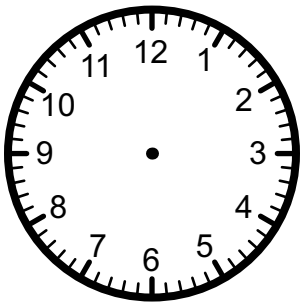

2:45

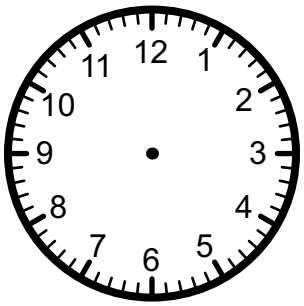

12:15

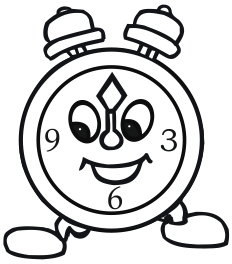

LEGGO L'OROLOGIO

Disegno le lancette

SOLUZIONI

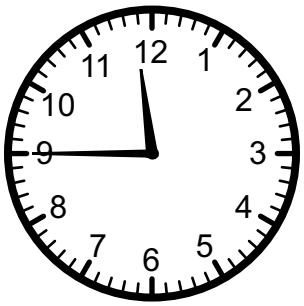

11:45

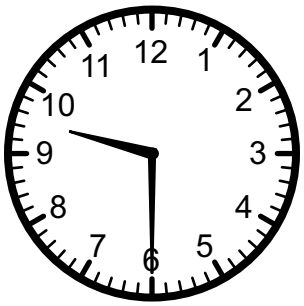

9:30

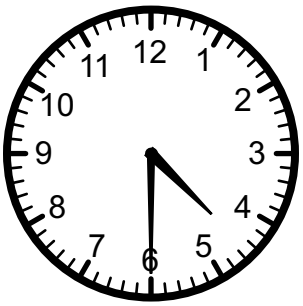

4:30

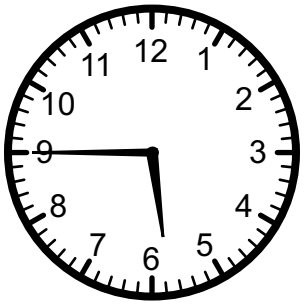

5:45

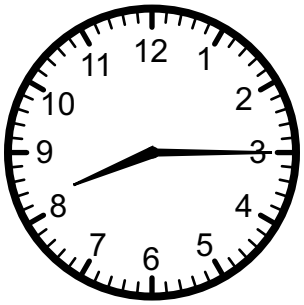

8:15

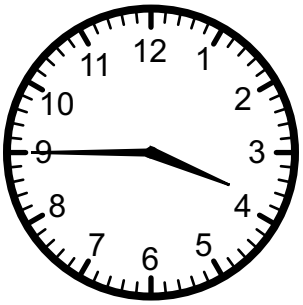

3:45

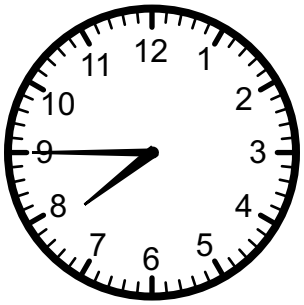

7:45

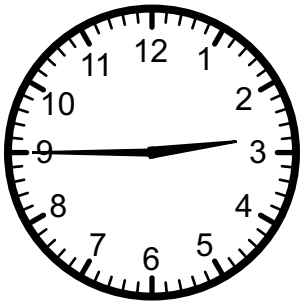

2:45

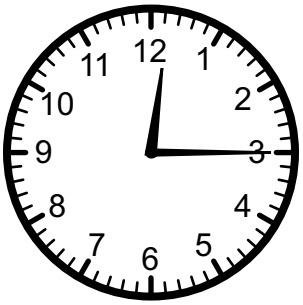

12:15

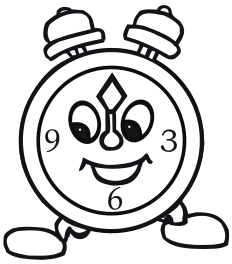

LEGGO L'OROLOGIO

Disegno le lancette

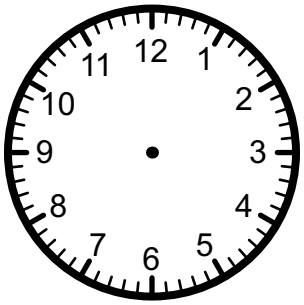

3:00

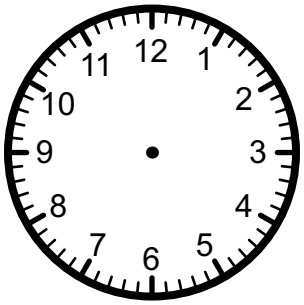

5:00

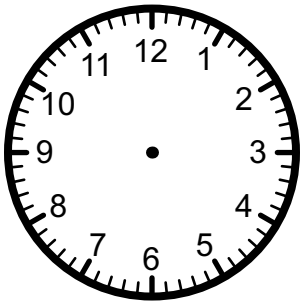

8:00

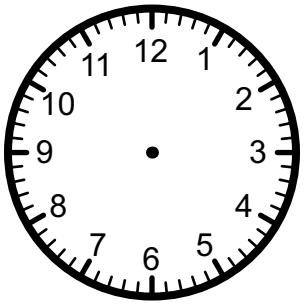

9:30

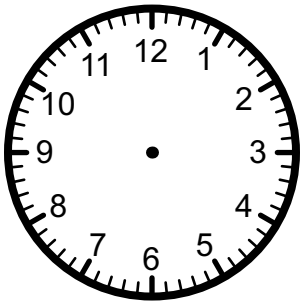

4:30

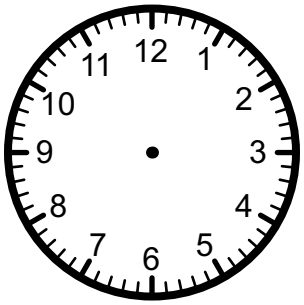

11:00

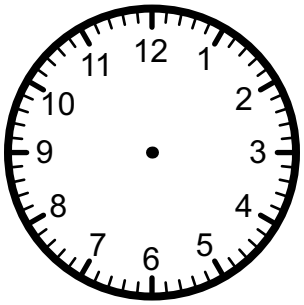

1:30

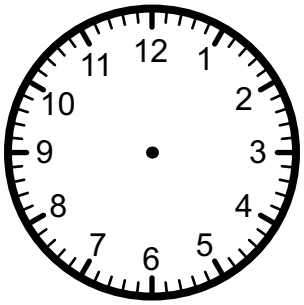

6:00

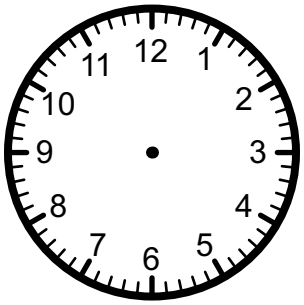

2:00

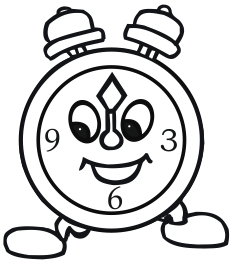

LEGGO L'OROLOGIO

Disegno le lancette

SOLUZIONI

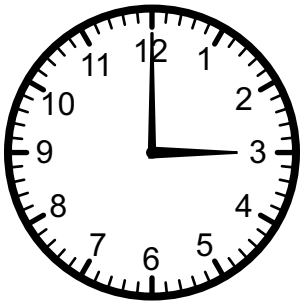

3:00

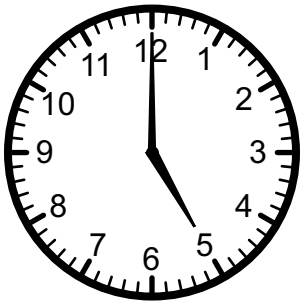

5:00

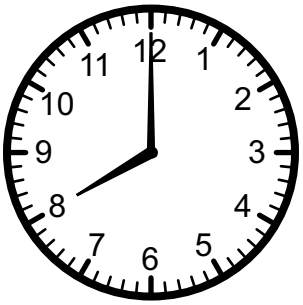

8:00

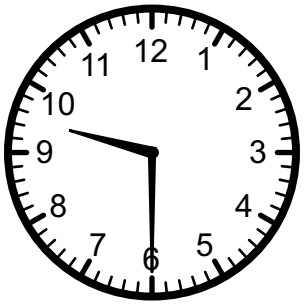

9:30

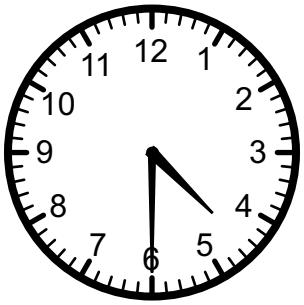

4:30

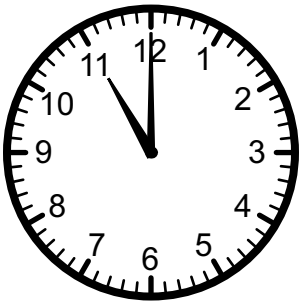

11:00

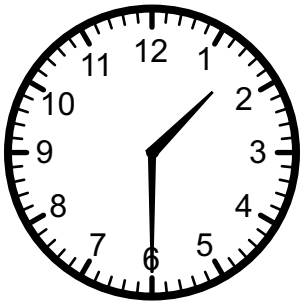

1:30

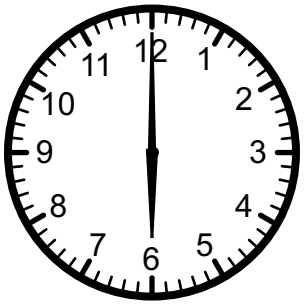

6:00

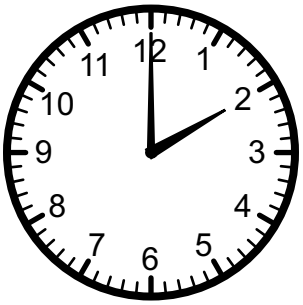

2:00

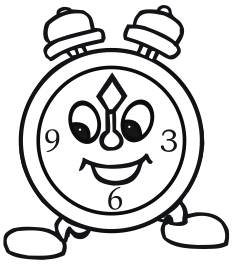

LEGGO L'OROLOGIO

Disegno le lancette

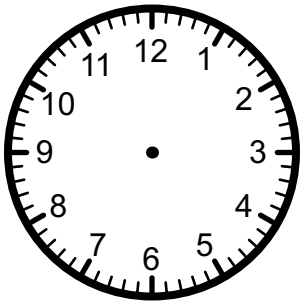

2:00

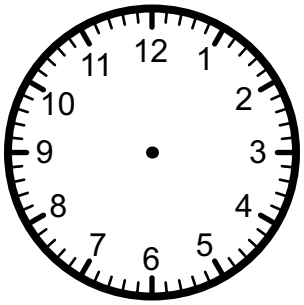

8:00

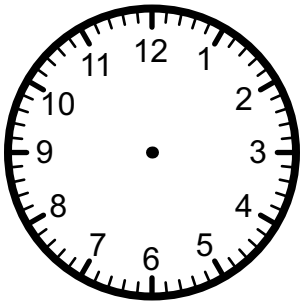

11:30

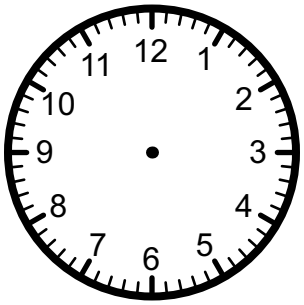

4:30

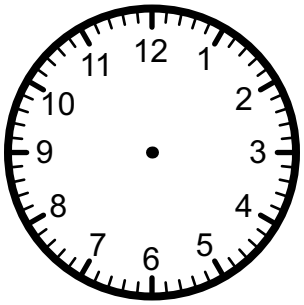

6:30

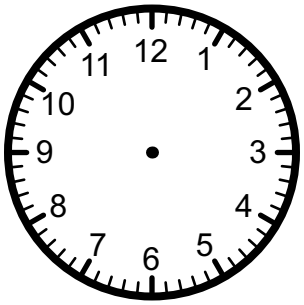

12:30

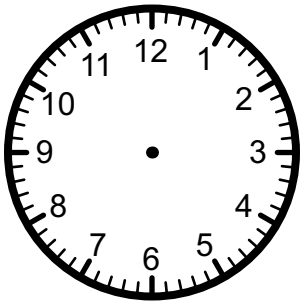

9:00

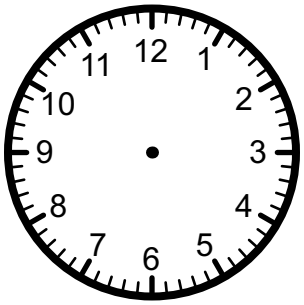

10:00

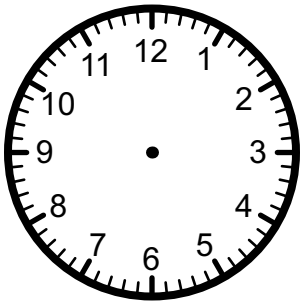

1:30

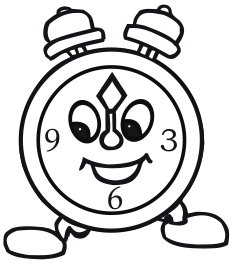

LEGGO L'OROLOGIO

Disegno le lancette

SOLUZIONI

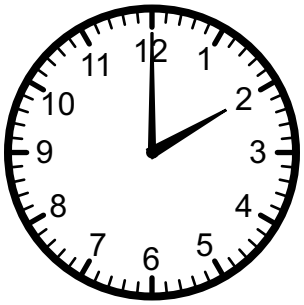

2:00

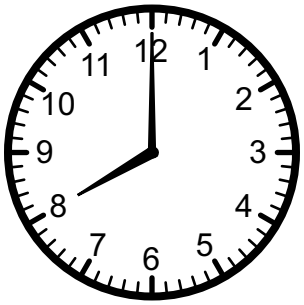

8:00

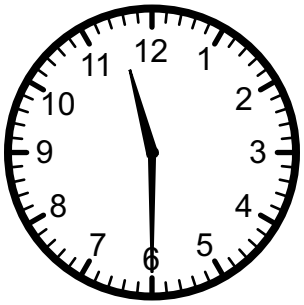

11:30

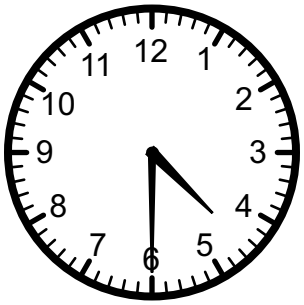

4:30

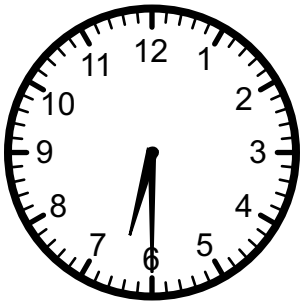

6:30

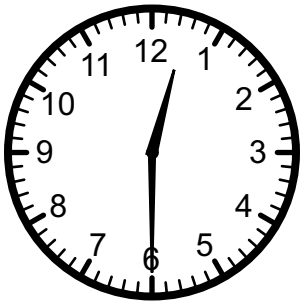

12:30

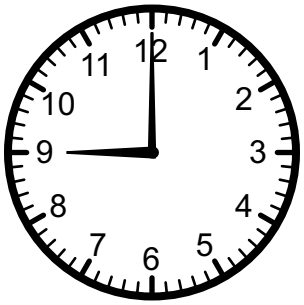

9:00

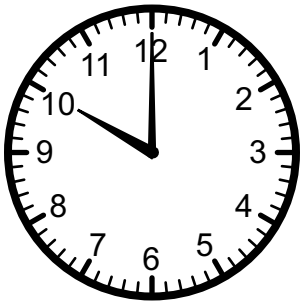

10:00

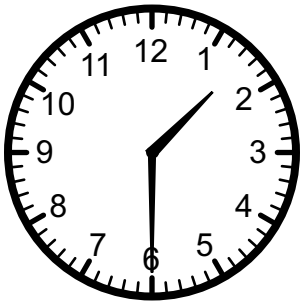

1:30